Monday 4th April 2022

actually

accidentally

purpose

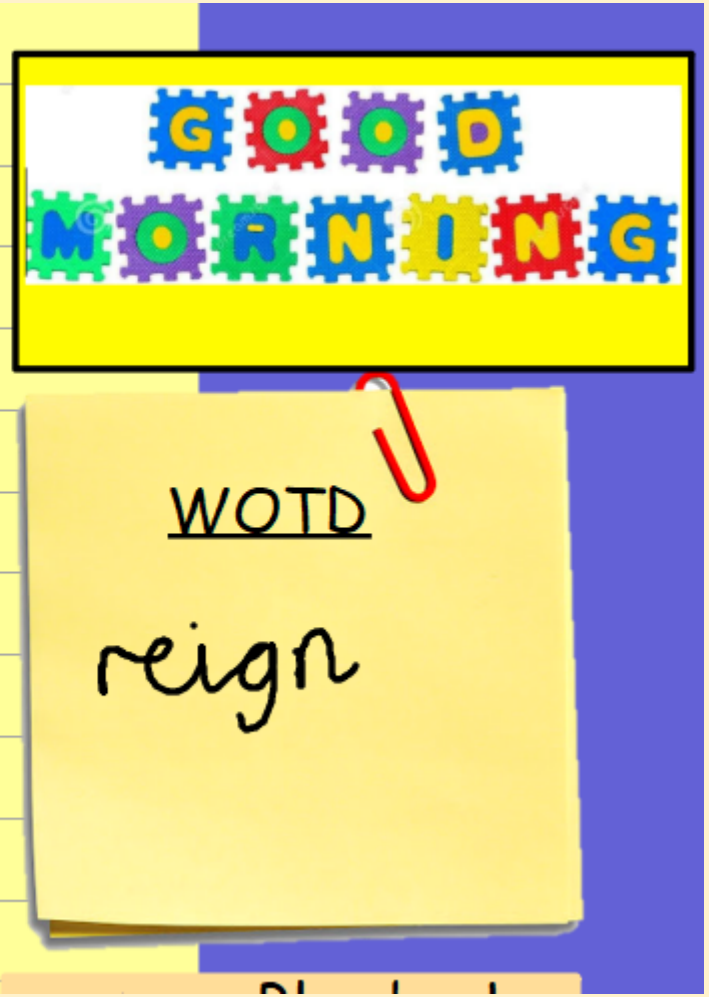

We will soon celebrate the reign of Queen Elizabeth II.

Can you write sentences using the spelling words

Monday 4th April 2022

I understand how to use speech A92

Today we will:

- introduce our new book
- recap dialogue
- identify four rules
- write sentences using speech

Key words

dialogue speech inverted commas

Monday 4th April 2022

I understand how to use speech.

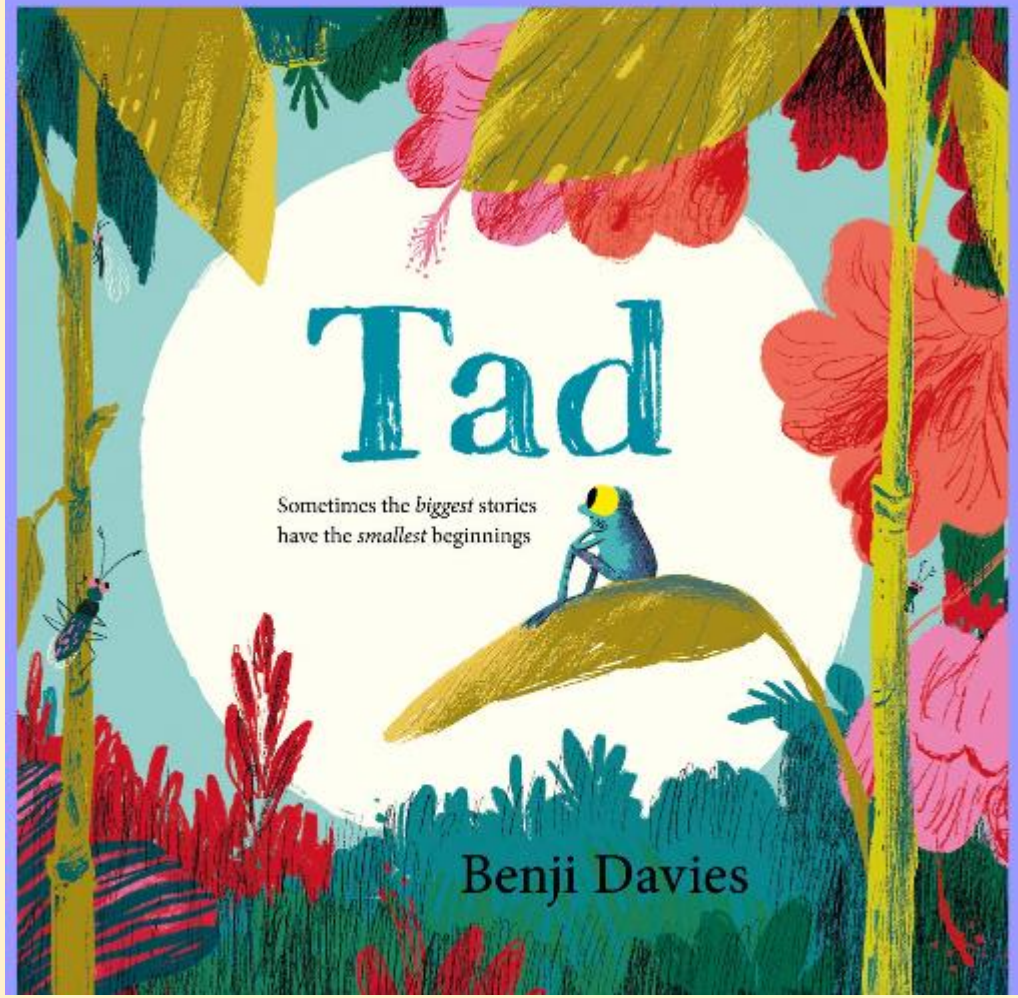

Let's make some predictions

Who do you think the main character is?

What do you think is going to happen?

Monday 4th April 2022

I understand how to use speech.

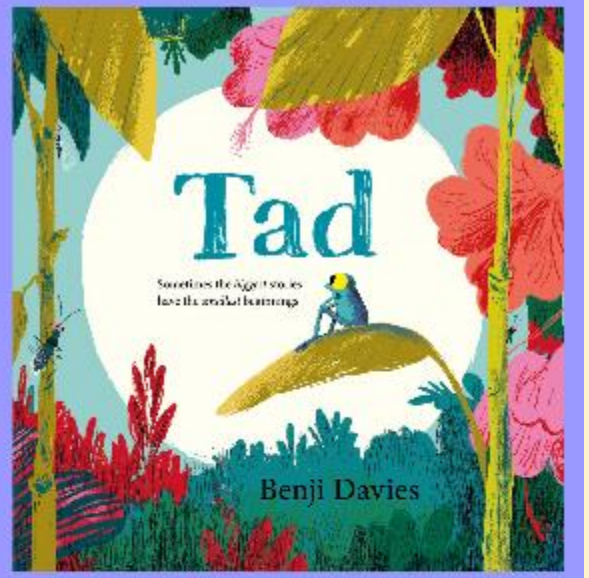

How can you tell when you reading a text?

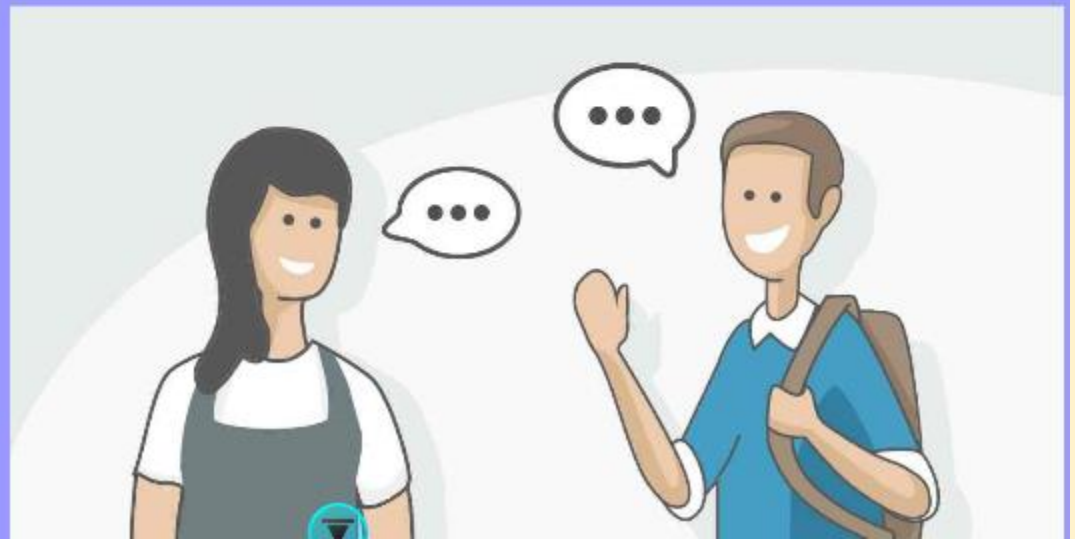

What is dialogue?

Monday 4th April 2022

I understand how to use speech.

Let's look at how speech is punctuated:

Swimming as fast as she could, Tad called out to the others, "Hey, wait for me!"

Tina asked the others, "Should we slow down for Tad?"

"No," they all answered cruelly. The other tadpoles were swimming further and further away.

"Please wait for me! I don't want to be eaten by Big Blub," Tad shouted desperately.

Monday 4th April 2022

I understand how to use speech.

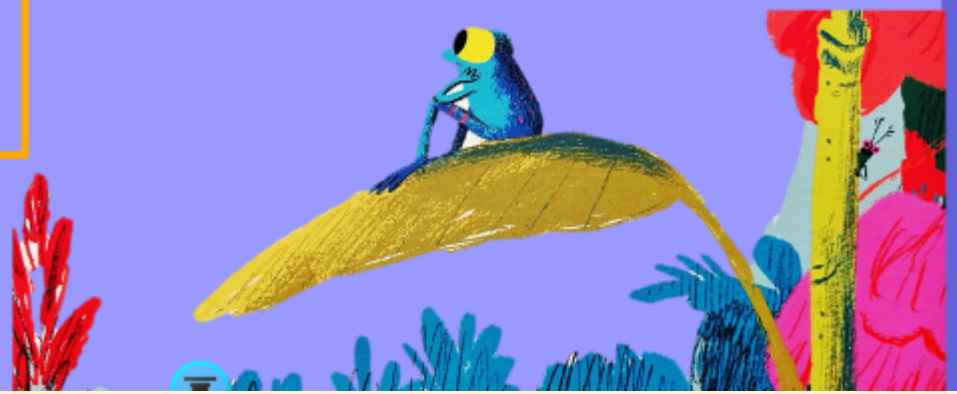

Write sentences that include the four rules.

Make sure you are using synonyms for said

Make sure you are using verbs to describe what the character is doing

- Speech marks
- New speaker, new line
- Punctuation before speech marks , ! ?
- Start speech with a capital letter

04.04.2022

STARTER for 10

x table practise

Watch the videos to support your learning: https://vimeo.com/464179514

OR chant/write out a timetable you are learning – how fast can you do it?

Mixed addition and subtraction problems

1

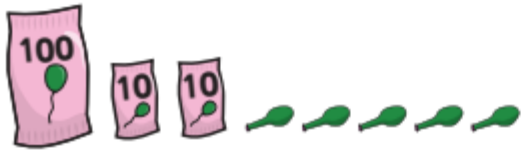

Mr Hall has these balloons.

a)

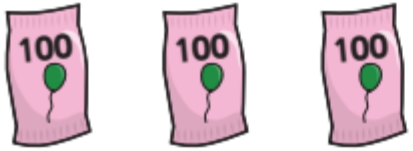

He buys these balloons.

How many does he have now?

☐ + ☐ = ☐

b)

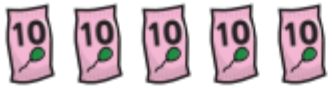

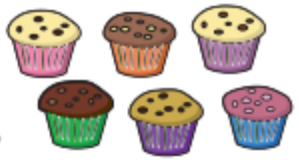

Then, Mr Hall buys some more balloons.

How many does he have now?

☐ + ☐ = ☐

c) Finally, he buys these balloons.

How many does Mr Hall have now?

☐ + ☐ = ☐

2 Sam has 42 muffins.

She sells 6 muffins.

How many muffins does she have left?

☐

3 A piece of string is 348 cm long.

Jack cuts off a piece 20 cm long.

a) How much string does he have left?

☐ cm

Jack cuts off another piece of string.

Now he has 278 cm of string left.

b) How long is the second piece of string?

☐ cm

© White Rose Maths 2020

4

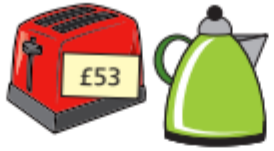

Miss Rose buys a toaster and kettle.

The kettle costs £12 more than the toaster.

How much do the toaster and kettle cost altogether?

£ ☐

5

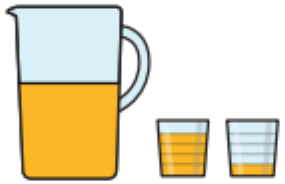

A jug contains 775 ml of juice.

Tommy pours two glasses of juice.

He pours 200 ml into one glass

He pours 50 ml into the other glass.

How much juice is left in the jug?

☐ ml

6

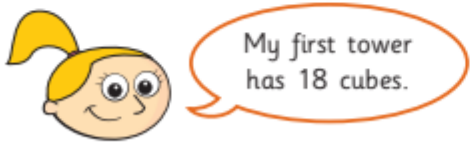

Eva has 100 cubes.

She uses them to make two towers.

She has 55 cubes left over.

How many cubes are in the second tower?

☐

7

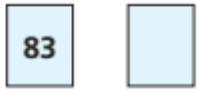

Here are two number cards.

The difference between the two cards is 70

What could the number on the other card be?

☐ or ☐

8

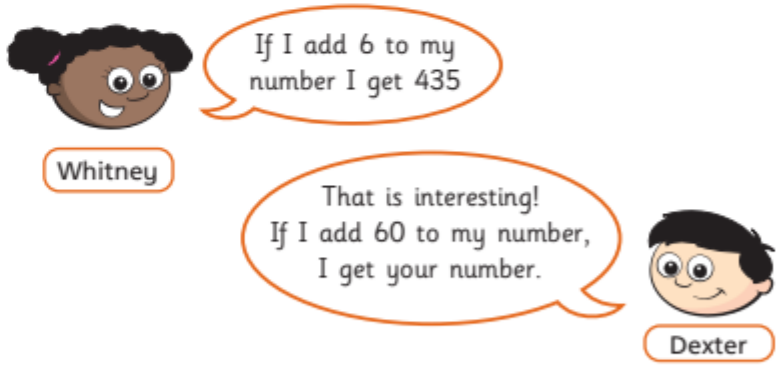

Whitney and Dexter are thinking of a number.

They are thinking of a different number.

What number is Dexter thinking of?

☐

Monday 4th April 2022

I understand that humans have different diets.

Healthy foods	
e.g. fruit	

Unhealthy foods	
e.g. chips	

Survey your family and friends about what foods they eat.

Put them into the tally chart

Monday 4th April 2022

I understand that humans have different diets.

We all have different diets.

We are born as omnivores but some people choose not to be.

Monday 4th April 2022

I understand that humans have different diets.

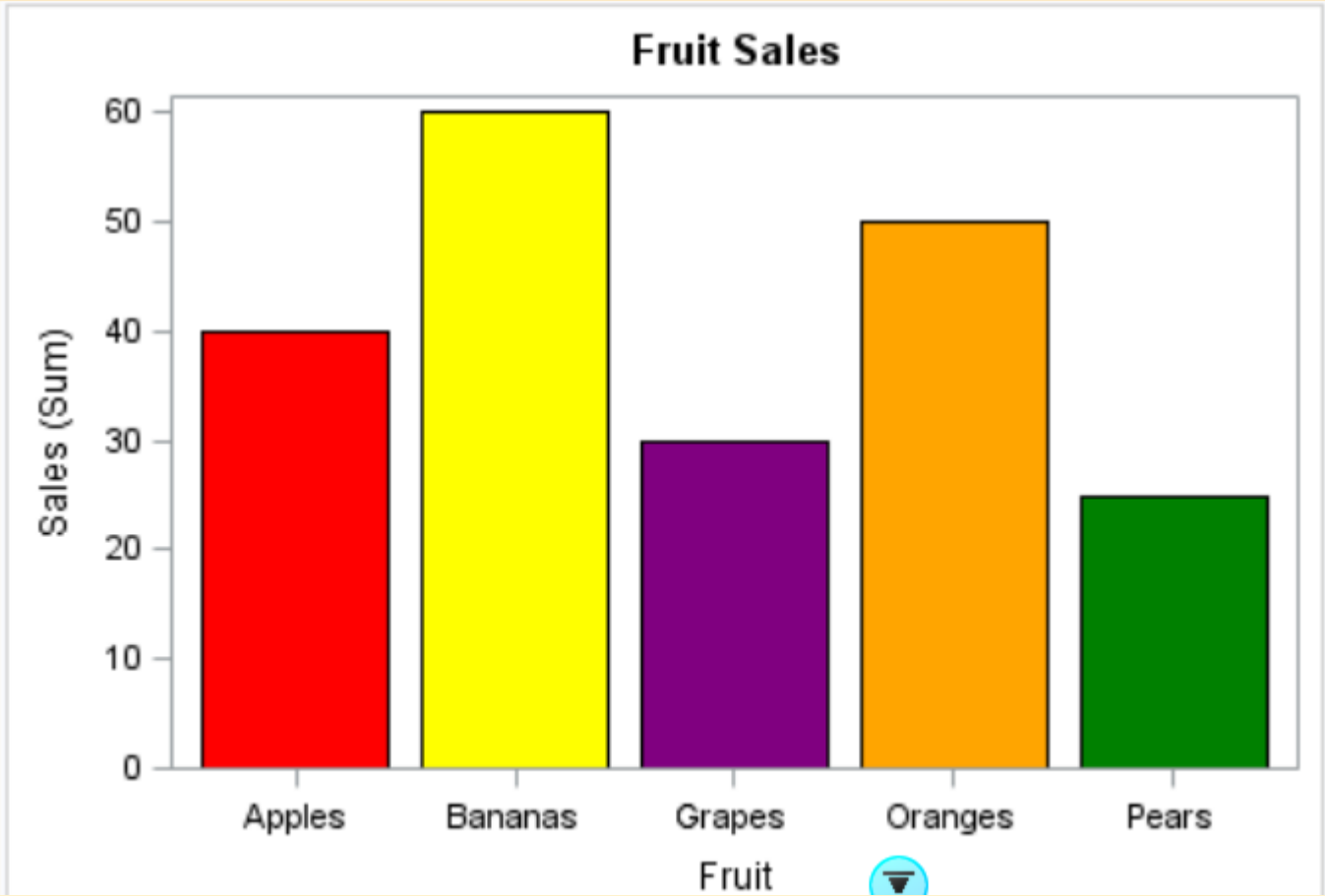

What does a bar chart require?

Monday 4th April 2022

I understand that humans have different diets.

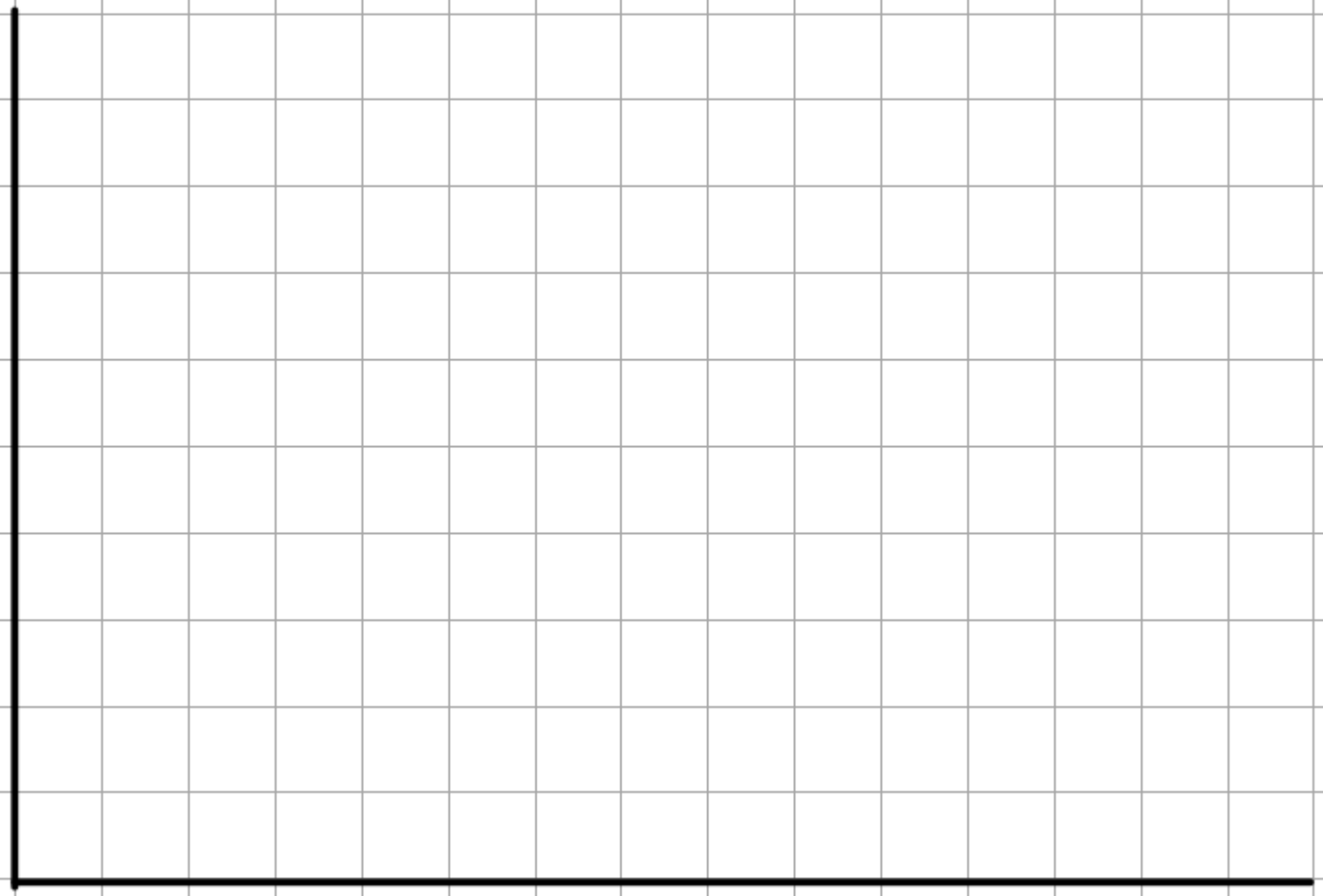

Put your tally chart data into the bar chart