Friday 1st April 2022

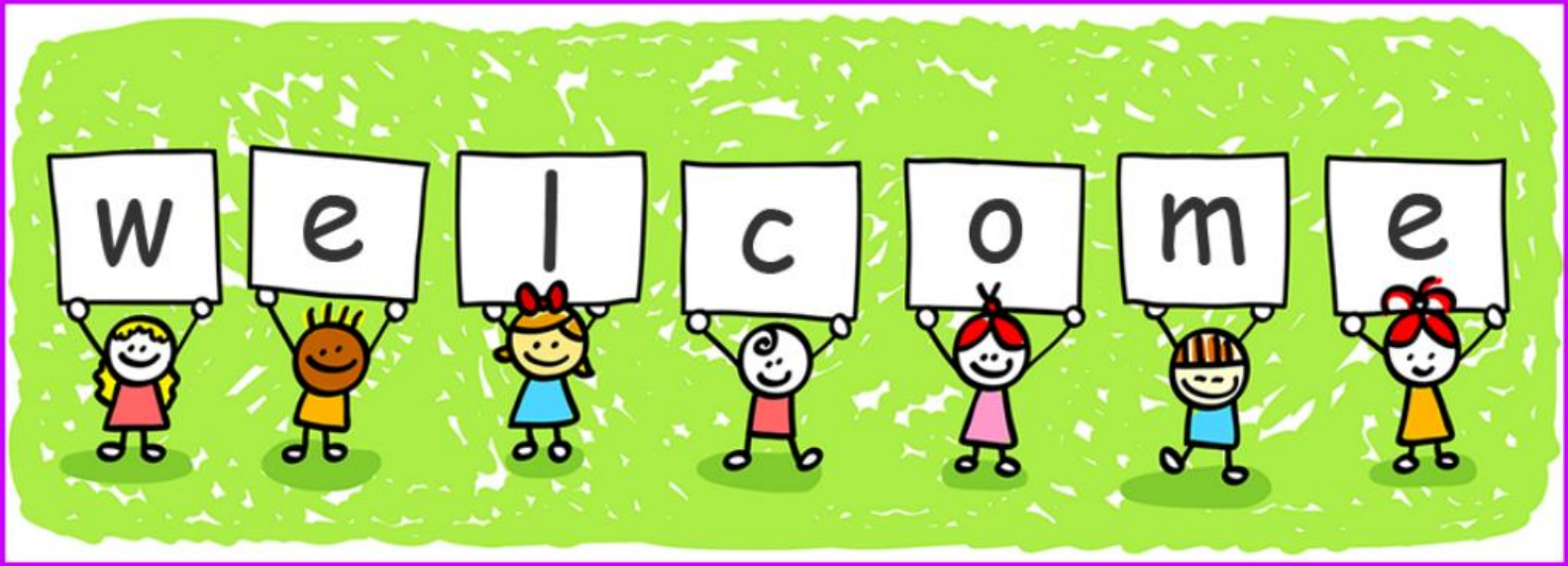

Year 2 Remote Learning

Literacy
9:00 – 10:15

Literacy
9:00 – 10:15

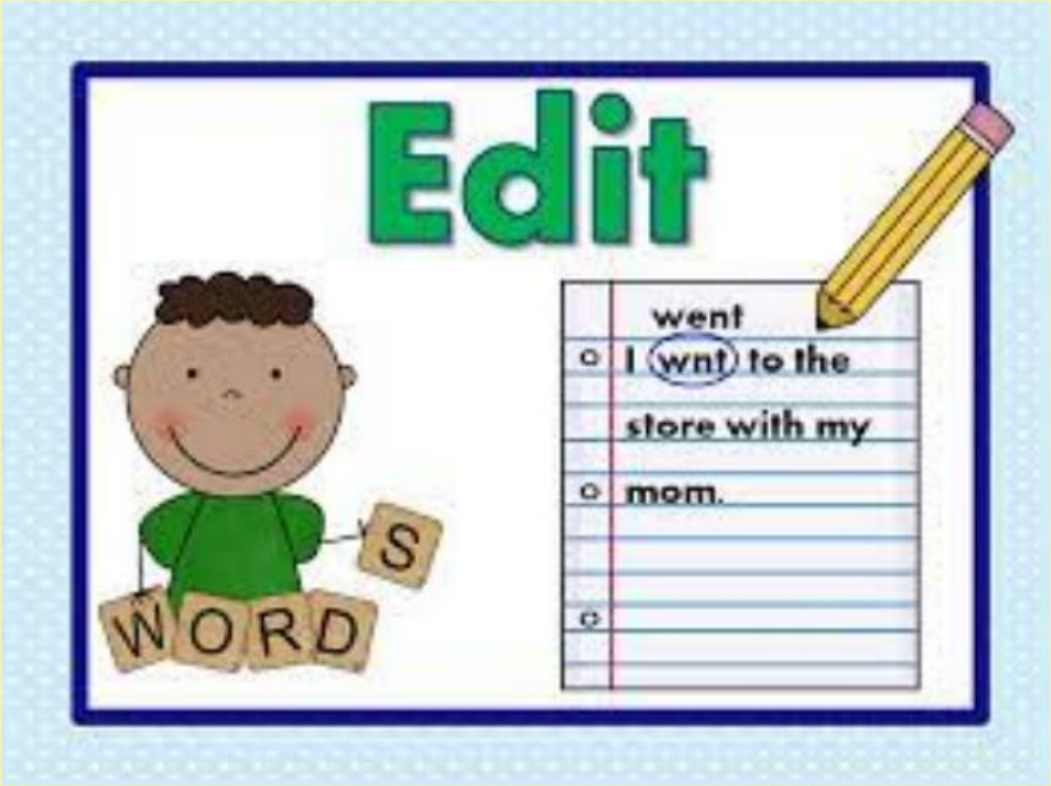

Lesson 5

Friday 1st April 2022

I can edit my writing. A47

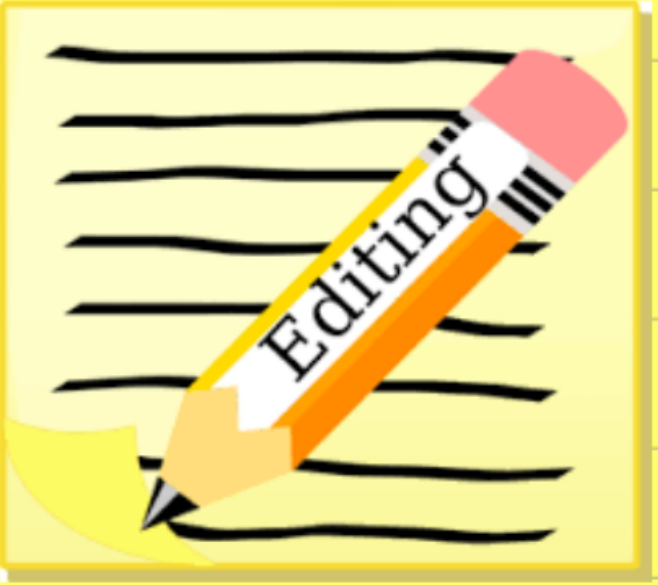

Have you included:

Capital letters

Finger spaces

Full stops

Adjectives

Spellings

Lesson 5

Friday 1st April 2022

I can edit my writing.

● mistake ✓ correct

It looks lighk youv had a bizy weak delivering

all your leters and getting bumped on the

head. Do you feal ok now! I hope youare

because id like to invight you too ...

Edit the sentences by fixing the spelling mistakes. Can you improve it by adding in noun phrases, conjunctions? What about questions or exclamations?

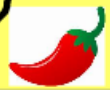

Lesson 4

Friday 1st April 2022

Edit your writing from yesterday thinking about the below features.

I can edit my writing. A47

Where will you go?

What date is it on?

What time? start and end

What will you do there?

What do you need to bring?

suffix words

contractions

You should inlcude:

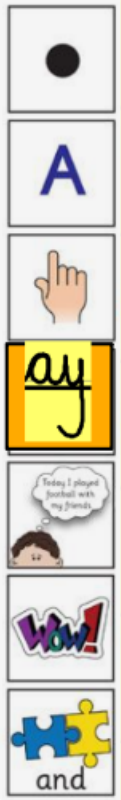

letter features

conjunctions

questions

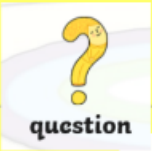

exclamations

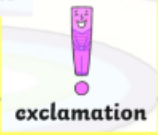

commands

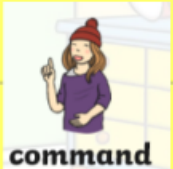

noun phrases

Maths

10: 45 – 11:45

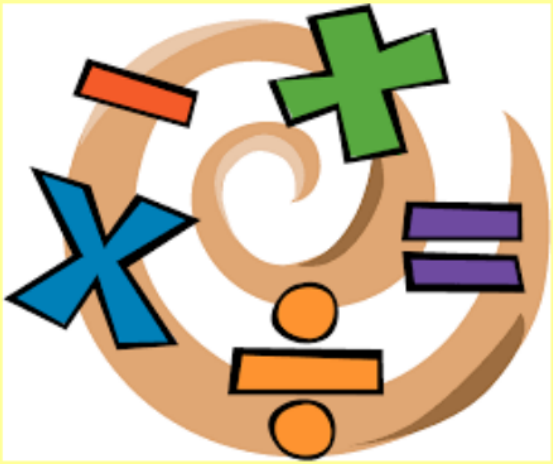

1. 4 .2 2

MATHS
10:45 - 11:45

I can solve a range of word problems.

7.

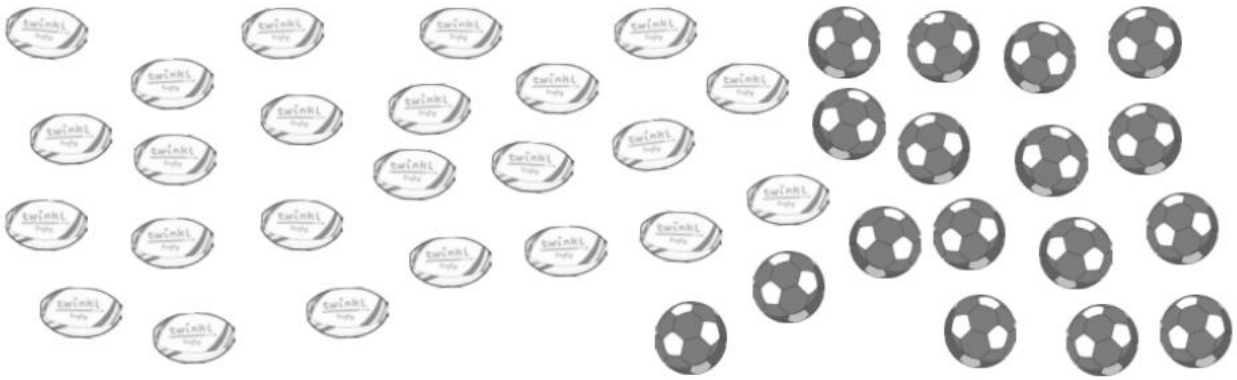

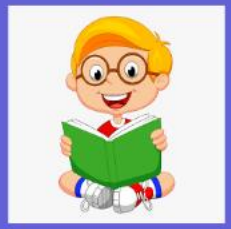

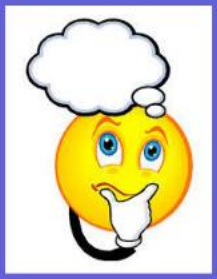

Here are 41 balls: 24 rugby balls and 17 footballs.

Addition	+
Subtraction	−
Multiplication	×
Division	÷

Check your answers

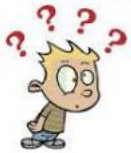

What is a word problem?

How can we solve them?

Do we just write the answer? Or can we show our working out?

MATHS
10:45 - 11:45

1. 4 .2 2

I can solve a range of word problems.

1.

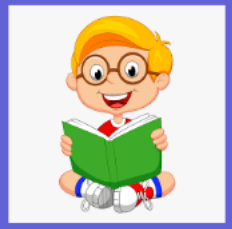

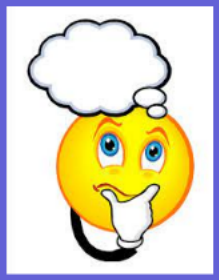

Tick the number sentences that are true.

5 ÷ 2 0= 4

20 x 4= 5

20 ÷5 =4

5 x 4= 20

Addition	+
Subtraction	−
Multiplication	×
Division	÷

Check your answers

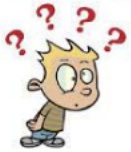

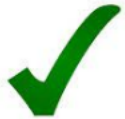

MATHS
10:45 - 11:45

1. 4. 2 2

I can solve a range of word problems.

2.

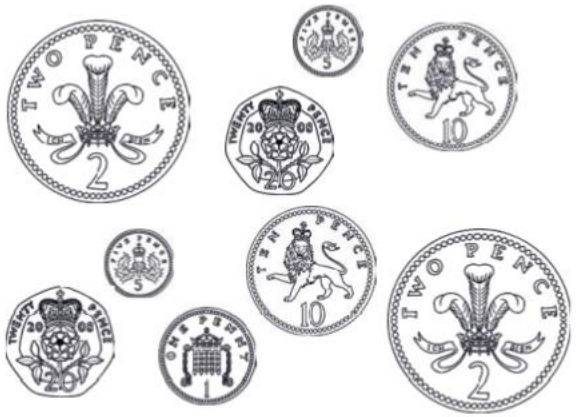

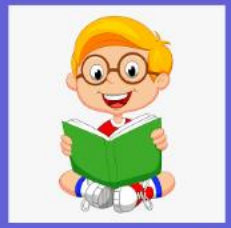

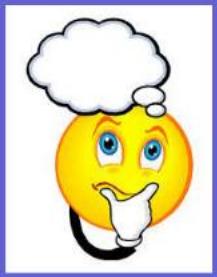

2. I have 75p to spend at the shop. If I buy a magazine for 35p how much money do I have left?

Addition	+
Subtraction	−
Multiplication	×
Division	÷

Check your answers

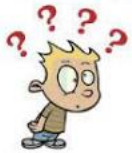

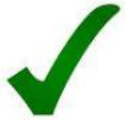

MATHS
10:45 - 11:45

1. 4. 2 2

I can solve a range of word problems.

3.

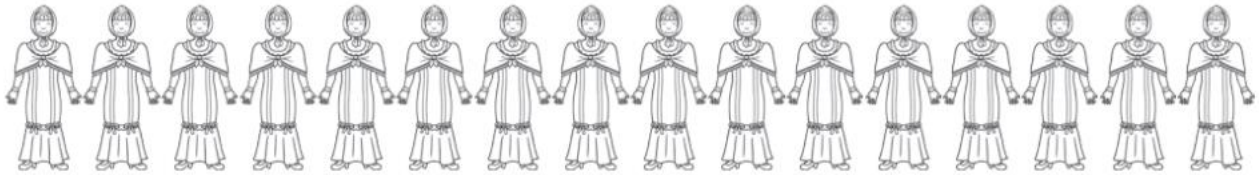

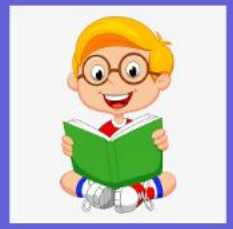

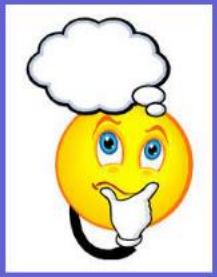

10. Here are 16 dolls. Schantie takes $\frac{3}{4}$ of the dolls to play with her friend.

How many dolls does Schantie share with her friend?

Addition	+
Subtraction	−
Multiplication	×
Division	÷

Check your answers

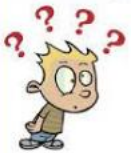

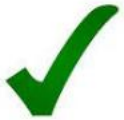

MATHS
10:45 - 11:45

1. 4. 2 2

I can solve a range of word problems.

4. 12. Write the missing numbers in this sequence.

23			53	63	73

5.

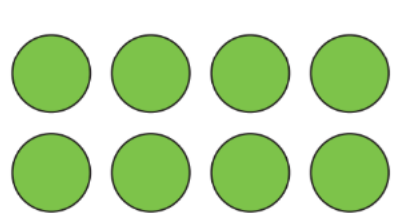

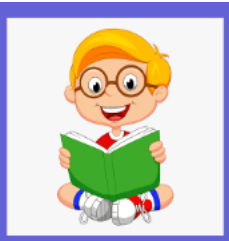

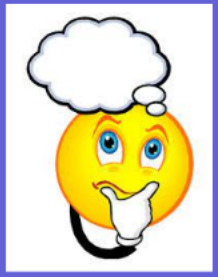

Write number sentences to match the array.

2 x ___ = ____

___ x 4 = _____

___ + ___ + ____+ ____ =

___ + ___ = ____

Addition +

Subtraction −

Multiplication ×

Division ÷

Check your answers

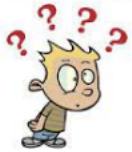

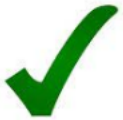

MATHS
10:45 - 11:45

1. 4. 2 2

I can solve a range of word problems.

6.

17. Tick the shapes where $\frac{1}{3}$ is shaded.

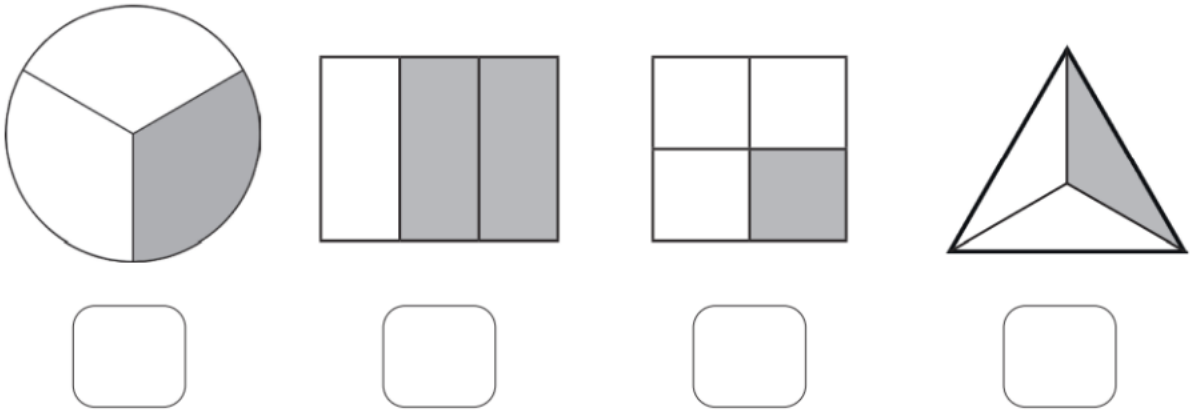

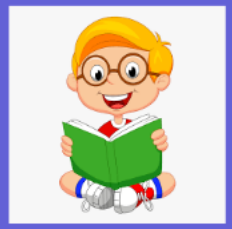

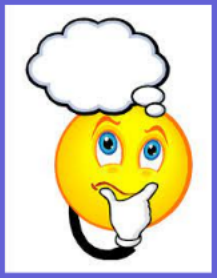

Addition	+
Subtraction	−
Multiplication	×
Division	÷

Check your answers

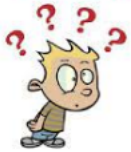

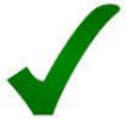

MATHS
10:45 - 11:45

1. 4. 2 2

I can solve a range of word problems.

7.

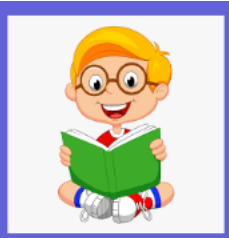

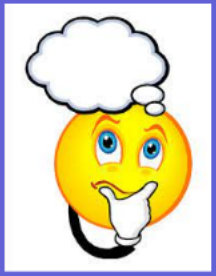

22. Here are some digit cards.

2	5	8	10

2 digit cards can be placed in this calculation to complete it. Write the numbers in the boxes.

$\square \times \square = 40$

Addition	+
Subtraction	−
Multiplication	×
Division	÷

Check your answers

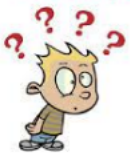

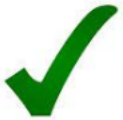

1. 4. 2 2

Your turn

MATHS
10:45 - 11:45

I can solve a range of word problems.

READ the questions carefully.

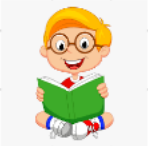

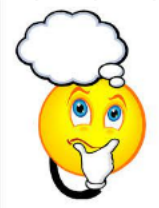

Addition	+
Subtraction	−
Multiplication	×
Division	÷

THINK about what it is asking you to do.

Does it have two steps?

Work out and **CHECK** your answers.

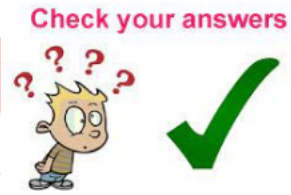

There are 72 tickets for the school play.

25 tickets are sold on Monday.

13 tickets are sold on Tuesday.

How many tickets are left?

Use the space to work out your answer and write your final answer in the box.

6.

a) Write 3 odd numbers:

b) Write 3 even numbers:

7.

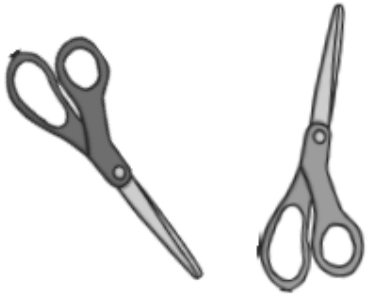

Ravi counts the scissors for his teacher. There are 24 right-handed pairs, and 7 left-handed pairs. How many pairs of scissors are there altogether?

8. Circle the shape that is a cylinder.

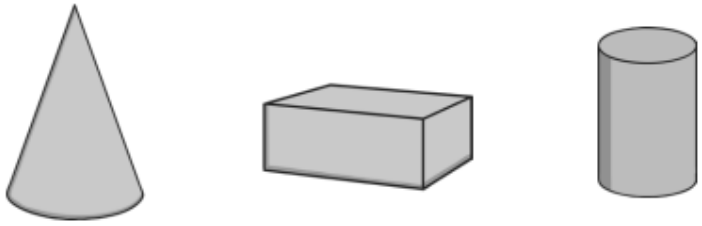

1 mark

1 mark

1 mark

1 mark

9. Circle the calculations that are the inverse of 67 – 29 = 38.

29 + 38 = 67 67 + 38 = 29 29 + 67 = 38 38 + 29 = 67

1 mark

10. Complete this calculation:

4 ☐ – ☐ 9 = 15

1 mark

11.

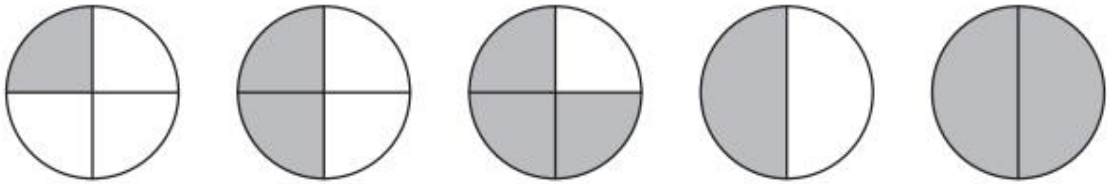

Circle the representations that show $\frac{1}{2}$ is equivalent to $\frac{2}{4}$.

1 mark

12. Jade collects 70 pencils from the school office. The pencils are in packs of 10. How many packs does Jade collect?

☐

1 mark

13.

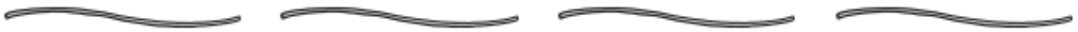

Ravi has a piece of string 20cm long. He cuts the string into quarters.

How long is each quarter?

1 mark

14.

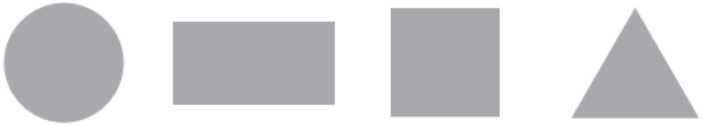

Here are 4 shapes:

Sort the shapes into shapes with a right angle and shapes with no right angle.
Draw the shapes into the correct box in the table below.

Shapes with a right angle	Shapes with no right angle

1 mark

15.

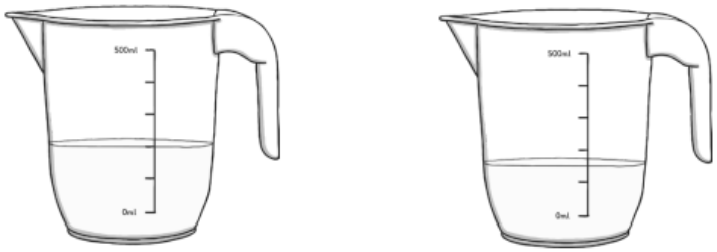

Here are 2 jugs containing juice.
Circle the jug containing the most juice.

1 mark

16. Here is a sequence. Write the missing numbers:

55	60	65		75	80		

17.

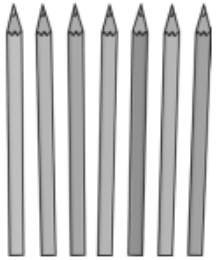

Ravi counts the colouring pencils in 2 trays in his classroom. There are 37 in one tray and 22 in the other. 15 of the pencils are broken.

How many colouring pencils are not broken?

2 marks

18. Complete this calculation.

☐ ÷ 2 = 12

1 mark

19. What number is the difference between 35 and 19? Circle the calculation that will give the correct answer.

19 – 35 = 35 – 19 =

1 mark

22.

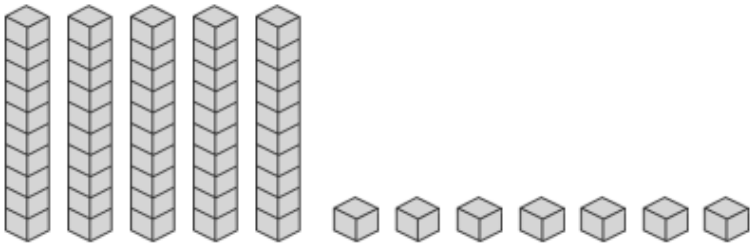

Here are some tens and ones.

What number do they represent?

1 mark

23.

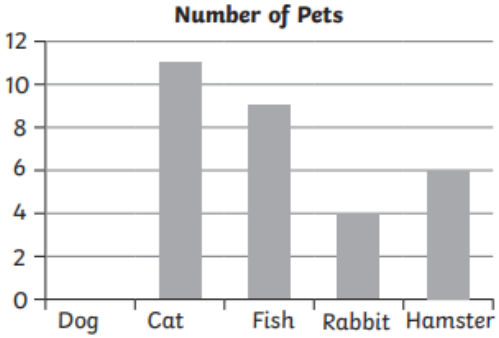

The children in a class record the pets they have at home in a tally chart.

Pet	Number of pets
Dog	𝍸 ||
Cat	𝍸 𝍸 |
Fish	
Rabbit	||||
Hamster	𝍸 |

Complete the tally chart and block graph.

2 marks

25.

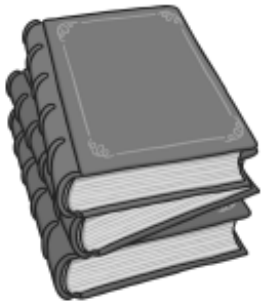

The teacher asks Ravi to share 35 story books equally on 5 tables.

How many books will Ravi put on each table? Write the calculation you would use to find the answer.

1 mark

26. The children in a class collect some coins. They have nine 5p coins and some copper coins worth 13p.
How much money have the children collected?

1 mark

30. Here is a sequence:

73
63
43
33
23

Fill in the missing number.

PSHE
2:00 - 2:15

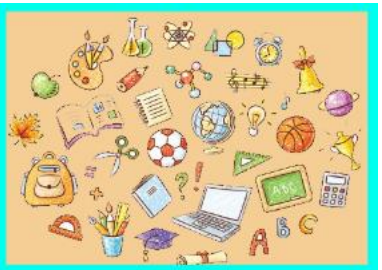

1.4.22

Recognising Risks

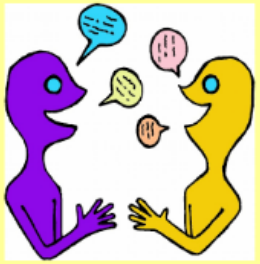

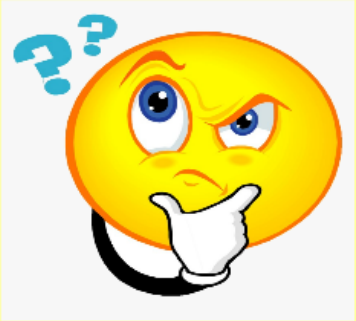

What does pressure mean?

What does resist mean?

Why is it important to resist pressure?

1.4.22

Recognising Risks

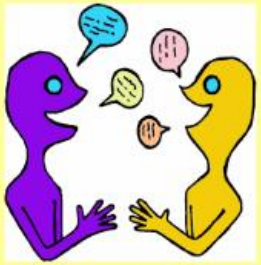

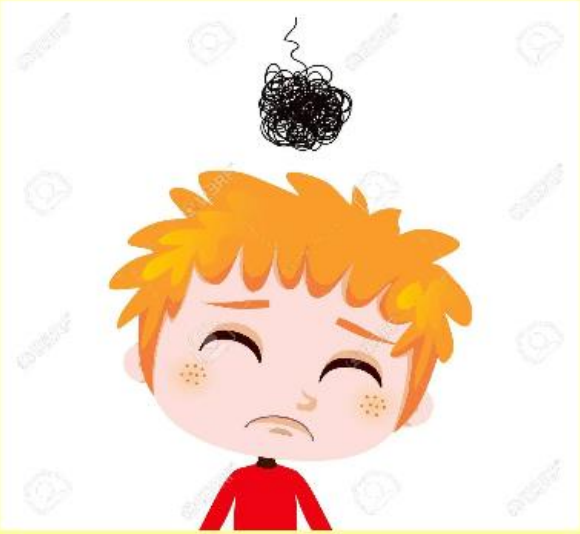

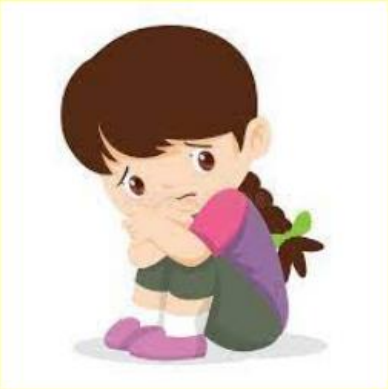

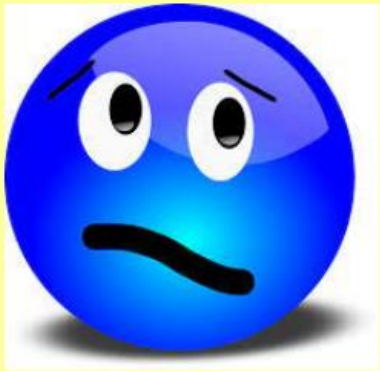

If you are:

worried
unsure
concerned
scared
sad

You must tell a trusted adult and they can help.

DT
2:15-3:00

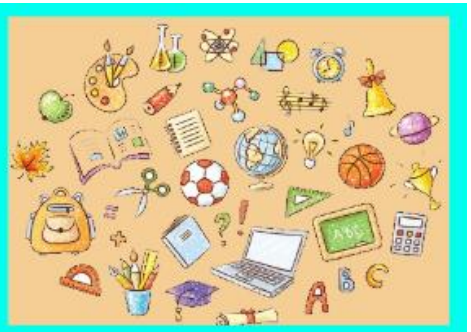

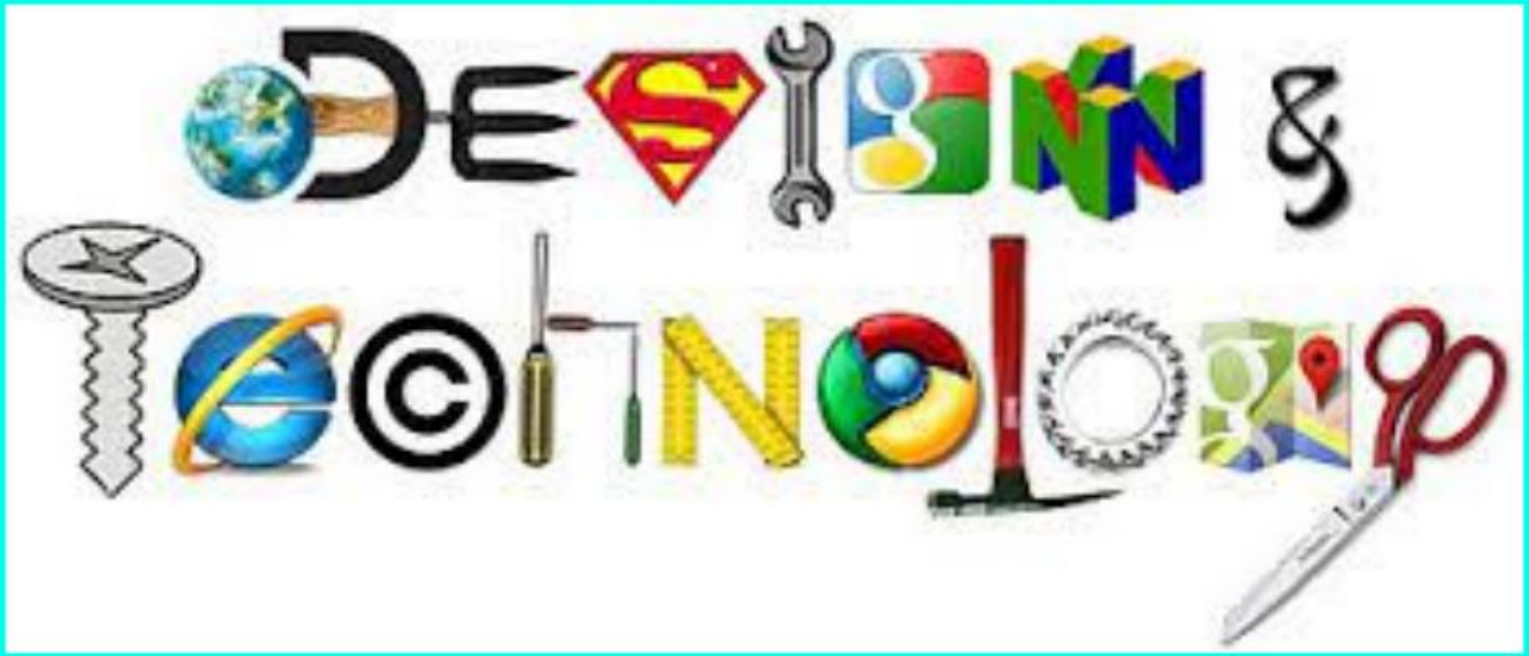

Using play dough or bluetac that you have at home make an octopus.

1.4.22

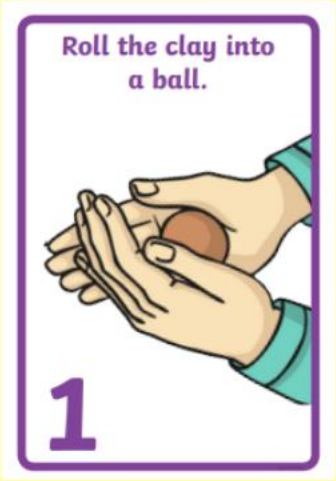

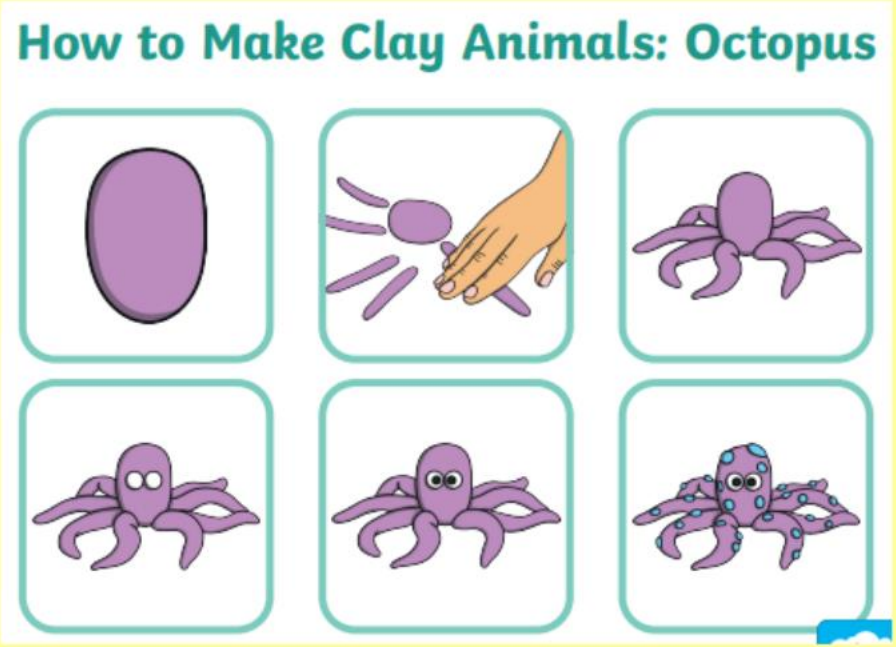

I can make an octopus.

To attach clay together

- ❑ Score-
- ❑ Slip-