Monday 28th March 2022

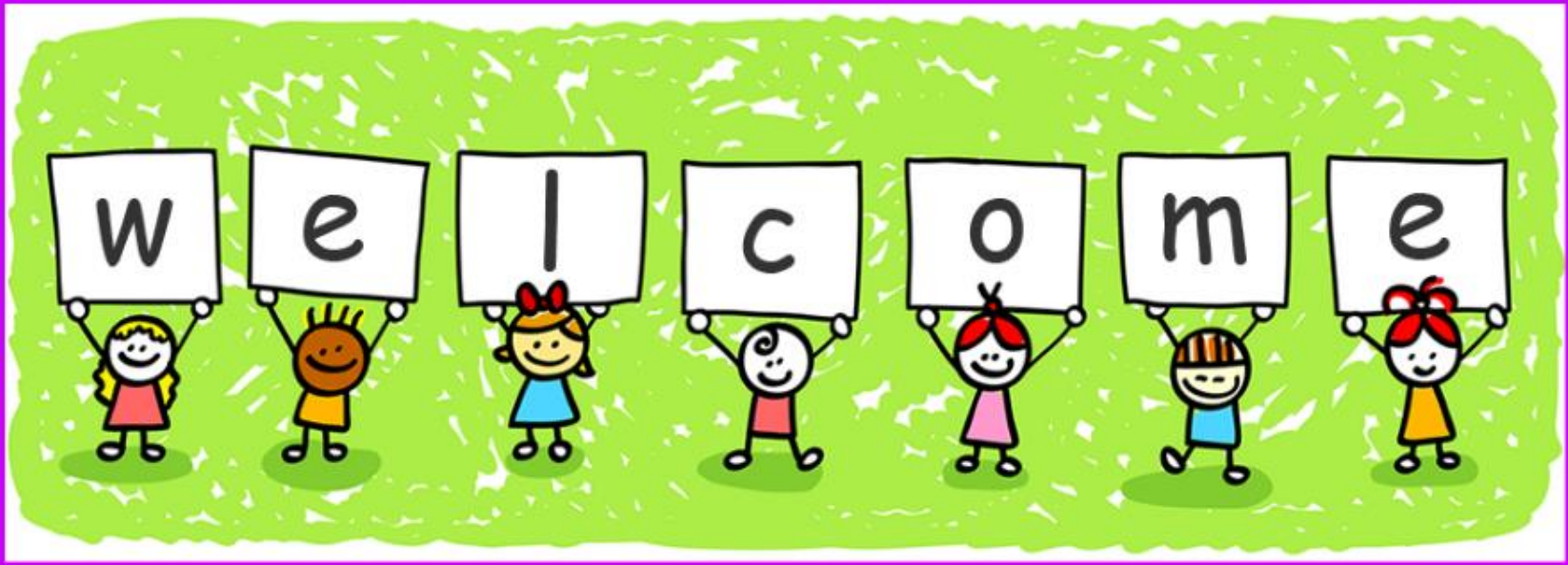

Year 2 Remote Learning

Literacy
9:00 – 10:15

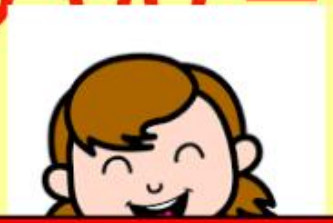

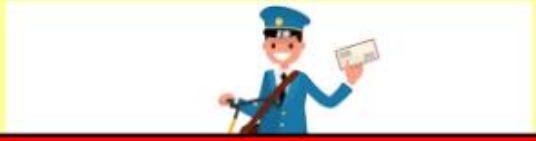

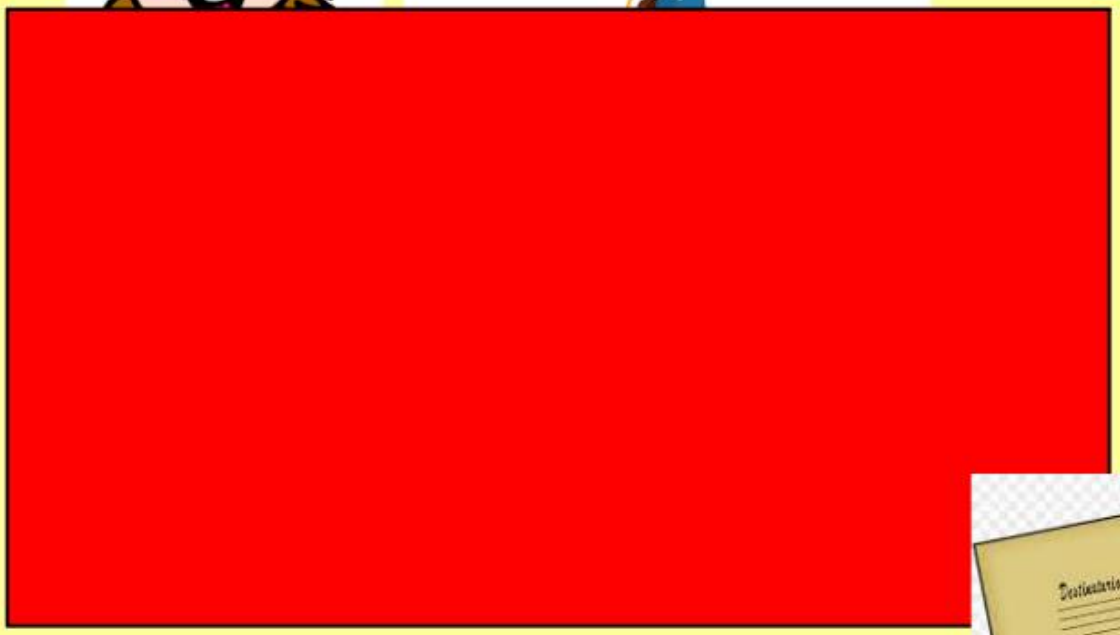

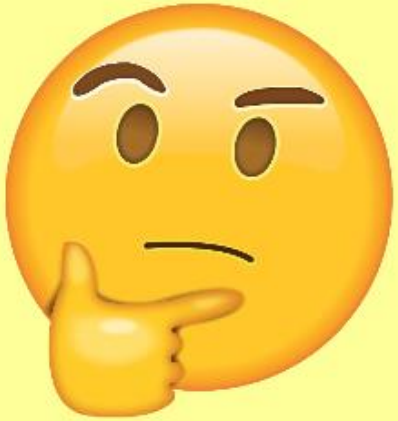

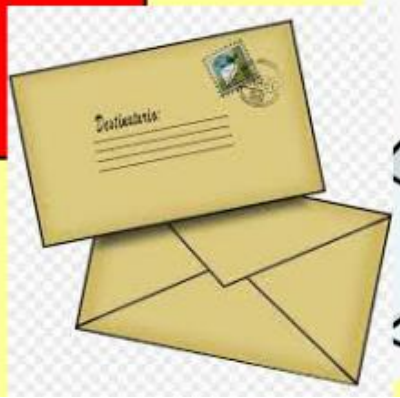

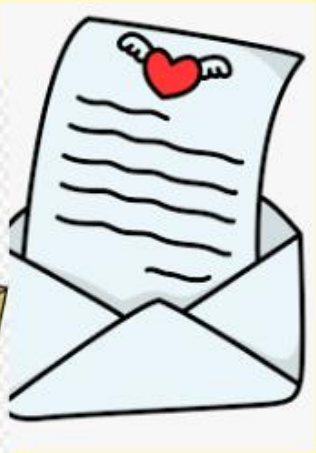

Can you guess our new story by looking at the picture clues?

What type of writing is this?

Lesson 1

Monday 28th March 2022

I can write a letter to say sorry.

A63 A59

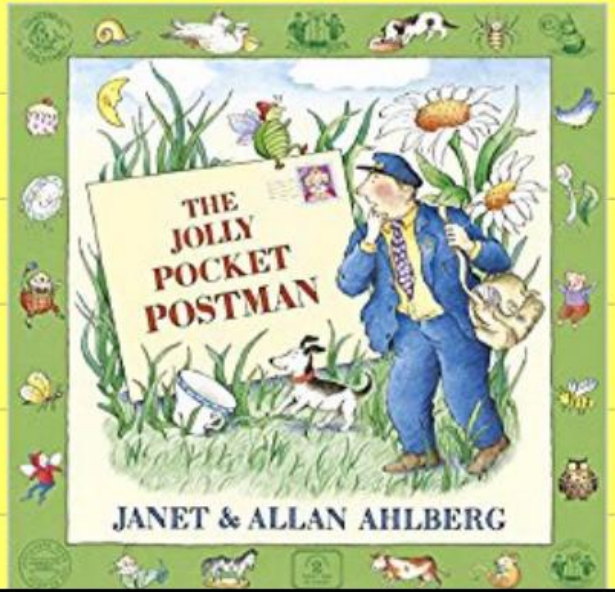

What could this story be about?

Let's read the beginning...

https://www.youtube.com/watch?v=gpeo_0yoD0k

Lesson 1

Monday 28th March 2022

I can write a letter to say sorry.

A63 A59

What should mother giant have done?

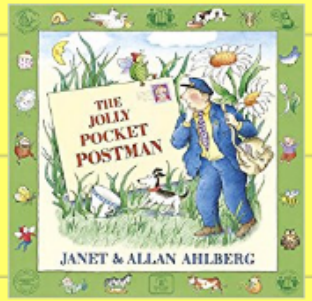

Let's look at the features of a letter 'sorry' letter.

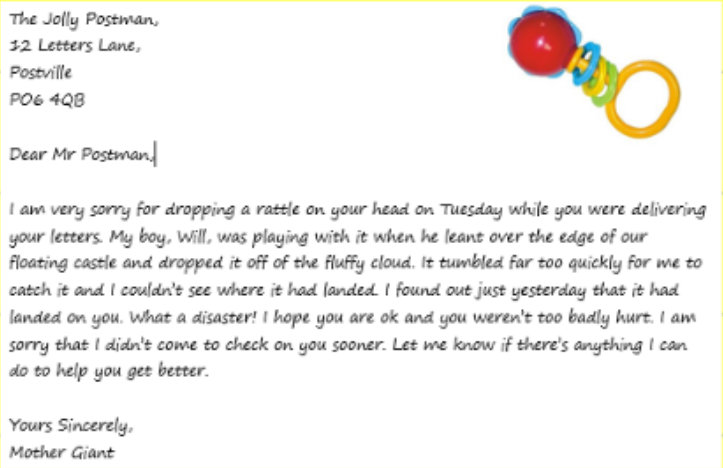

The Jolly Postman,
32 Letters Lane,
Postville
PO6 4QB

Dear Mr Postman,

I am very sorry for dropping a rattle on your head on Tuesday while you were delivering your letters. My boy, Will, was playing with it when he leant over the edge of our floating castle and dropped it off of the fluffy cloud. It tumbled far too quickly for me to catch it and I couldn't see where it had landed. I found out just yesterday that it had landed on you. What a disaster! I hope you are ok and you weren't too badly hurt. I am sorry that I didn't come to check on you sooner. Let me know if there's anything I can do to help you get better.

Yours Sincerely,
Mother Giant

The Jolly Postman,
12 Letters Lane,
Postville
PO6 4QB

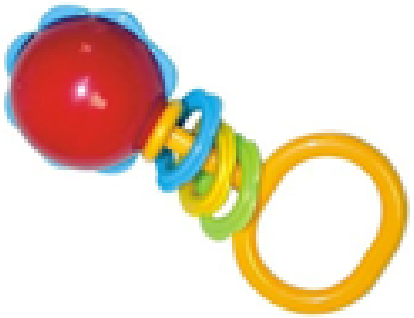

Dear Mr Postman,

I am very sorry for dropping a rattle on your head on Tuesday while you were delivering your letters. My boy, Will, was playing with it when he leant over the edge of our floating castle and dropped it off of the fluffy cloud. It tumbled far too quickly for me to catch it and I couldn't see where it had landed. I found out just yesterday that it had landed on you. What a disaster! I hope you are ok and you weren't too badly hurt. I am sorry that I didn't come to check on you sooner. Let me know if there's anything I can do to help you get better.

Yours Sincerely,
Mother Giant

Lesson 1

Monday 28th March 2022

I can write a letter to say sorry.

A63 A59

The Jolly Postman,
12 Letters Lane,
Postville
PO6 4QB

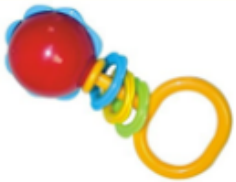

Dear Mr Postman,

I am very sorry for dropping a rattle on your head on Tuesday while you were delivering your letters. My boy, Will, was playing with it when he leant over the edge of our floating castle and dropped it off of the fluffy cloud. It tumbled far too quickly for me to catch it and I couldn't see where it had landed. I found out just yesterday that it had landed on you. What a disaster! I hope you are ok and you weren't too badly hurt. I am sorry that I didn't come to check on you sooner. Let me know if there's anything I can do to help you get better.

Yours Sincerely,
Mother Giant

What features can you label?

Lesson 1

Monday 28th March 2022

I can write a letter to say sorry.

Complete the letter thinking about key features.

Briar Avenue,
Streetly,
Sutton Coldfield
B74 3HX

Dear Mum,

I'm sorry about the time I broke your _____, _____ vase. What a disaster it was! I was being silly _____ I was excited about my birthday party _____ I know I shouldn't have been running _____ly inside. Next time, I'll be much more careful _____ I'm in the house so that nothing gets broken. I'll also save my pocket money to buy you a new vase ____ you would like one. Can you accept my appology?

Yours sincerely, _____

Lesson 1

Monday 28th March 2022

I can write a letter to say sorry. A63 A59

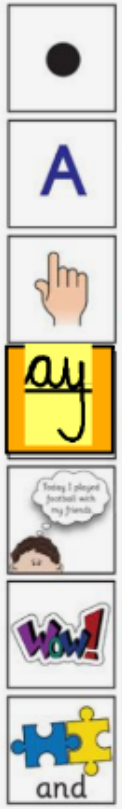

Write a sorry letter to someone including the key features below.

Briar Avenue,
Streetly,
Sutton
Coldfield
B74 3HX

Write in full sentences using conjunctions and because

Write a letter including the correct features, statements and exclamations.

Write a letter including the correct features, statements, commands, questions and exclamations.

Remember:
- Address
-Dear
-Yours Sincerely

Maths

10: 45 – 11:45

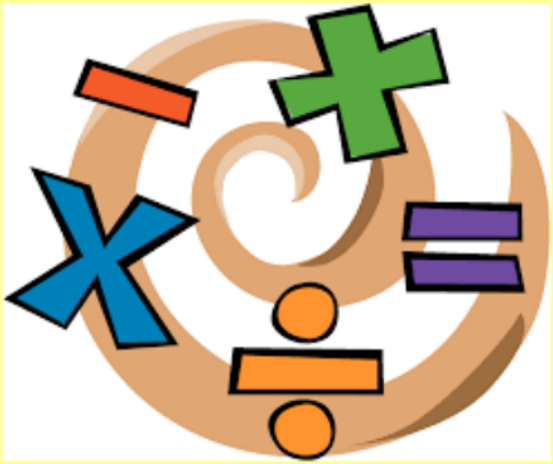

Practise your times tables by playing hit the button.

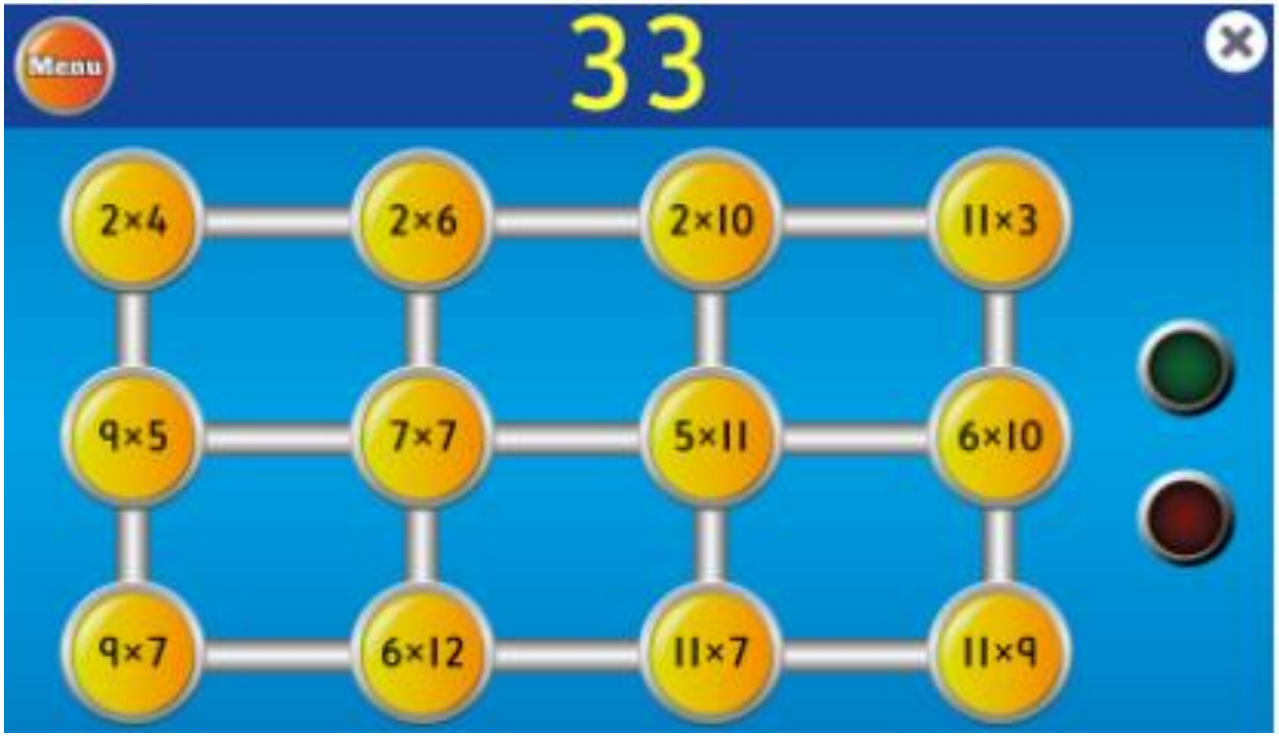

https://www.topmarks.co.uk/maths-games/hit-the-button

28.3.22

MATHS
10:45 - 11:45

I can make a tally chart.

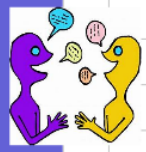

A 46

Let's talk about the new maths vocabulary that will help us learn today.

few fewer fewest less least

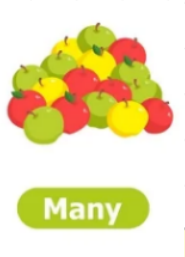

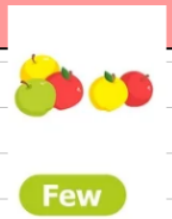

more most

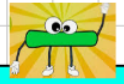

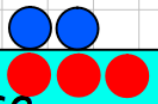

difference

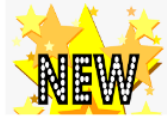

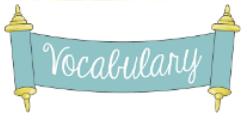

how many more/less ____than _____

tally
data
total

28.3.22

MATHS
10:45 - 11:45

I can make a tally chart.

Favorite Pets		
Pet	Tally Marks	Number
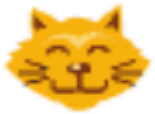	𝍸 𝍸	10
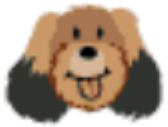	𝍸	4
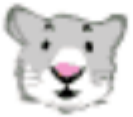	𝍸 I	6

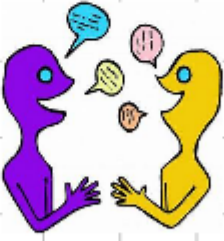

What is a tally chart?

Why do we use them?

Let's watch

28.3.22

MATHS
10:45 - 11:45

I can make a tally chart.

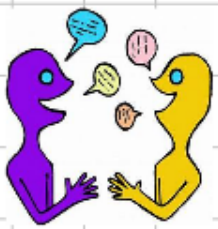

Let's make a tally chart of our favourite colours.

Colour	Tally	Total
Red		
Blue		
Green		
Pink		
Orange		
Yellow		
Purple		

Questions to answer

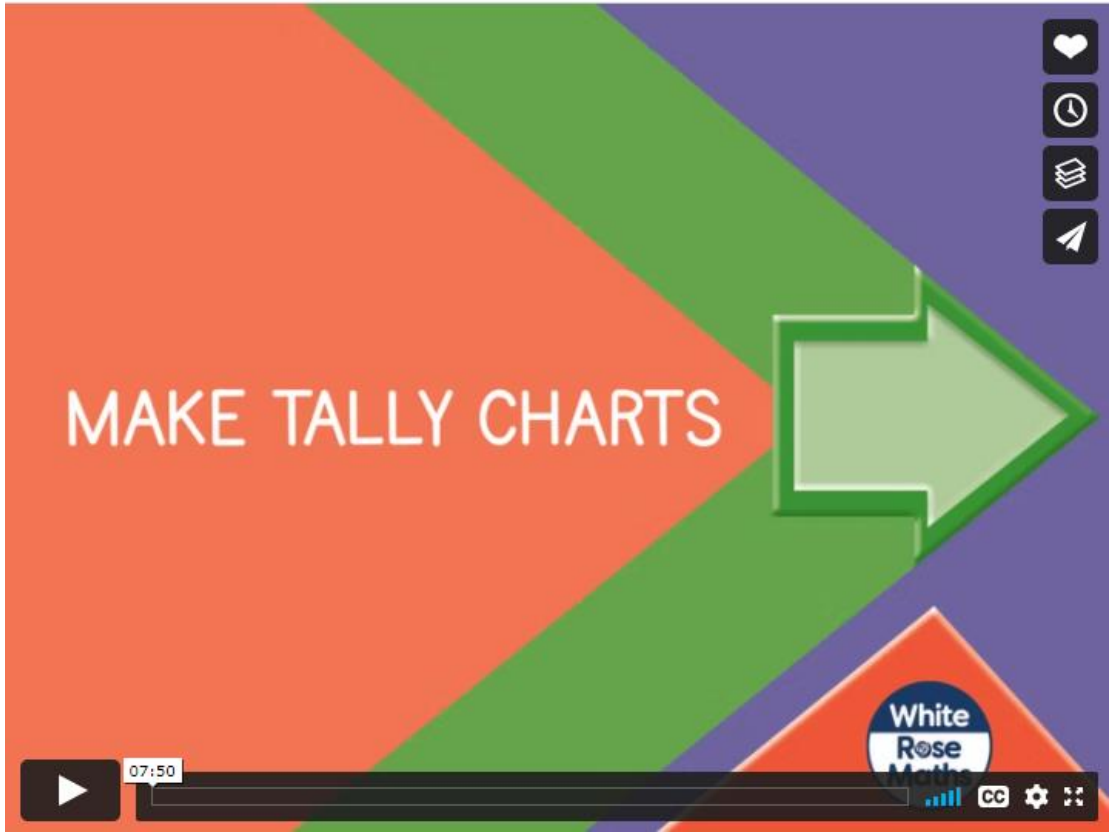

Which colour is the **most** popular?

Which colour is the **least** popular?

What is the **total** number of children who liked red and blue?

How **many more** children preferred ____ to _____?

Click on the link to watch and learn.

https://vimeo.com/501671369

Make tally charts

1 Draw tally marks to represent each number.

a) 5 ☐

b) 10 ☐

c) 4 ☐

d) 16 ☐

2

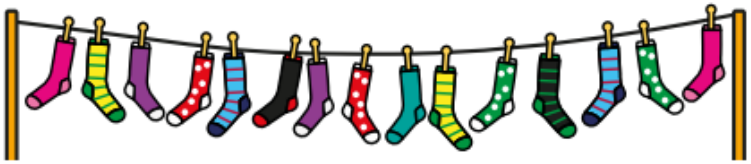

There are some socks on a washing line.

The socks are spotty, stripy or plain.

Complete the tally chart.

Sock	Tally
spotty	
stripy	
plain	

3

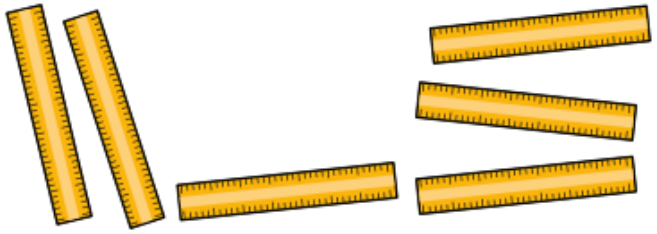

Class 2 tally the number of pencils, rubbers and rulers they have.

Item	Tally
pencils	IIII
rubbers	~~IIII~~ IIII
rulers	~~IIII~~ I

Draw the items. The rulers have been drawn for you.

4

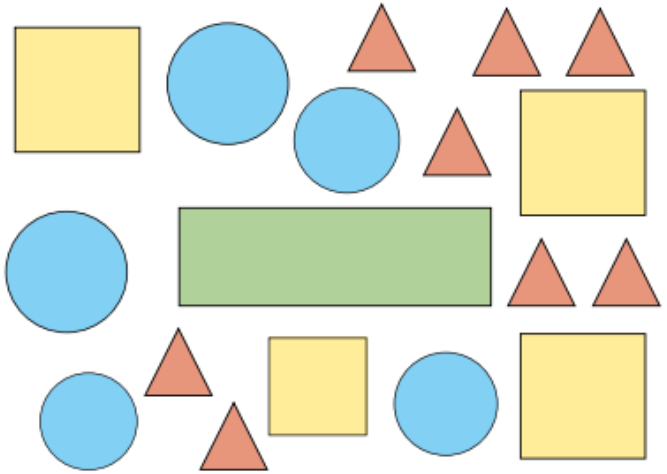

Here are some shapes.

a) Complete the tally chart to show how many of each shape there are.

Shape	Tally	Total

b) How did you do the tallying?
Compare with a partner.

5 Whitney, Teddy and Jack tally how many jumps they can do in a minute.

Jumps	Tally	Total
Whitney	~~IIII~~ I	
Teddy	IIIIIIII	
Jack	IIII	

a)

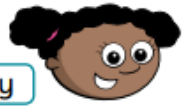

Whitney

My total is 11

Do you agree with Whitney? _____

Explain your reasons.

b) How could Teddy's tallying be improved?

_____

6 Make a tally chart for a topic of your choice.

Compare answers with a partner.

© White Rose Maths 2019

28.3.22

MATHS
10:45 - 11:45

I can make a tally chart.

True or False?

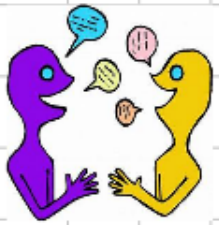

This tally chart shows 12 children have a pet dog.

Pet	Total
Cat	𝍸 |
Rabbit	||||
Dog	𝍸 𝍸 ||
Fish	𝍸 𝍸 𝍸 |

What else does this tally chart tell you?

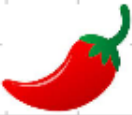

How many more people have cats than rabbits?

Handwriting

Monday 28th March 2022

b

e

be

be

28.3.22

I know what an algorithm is.

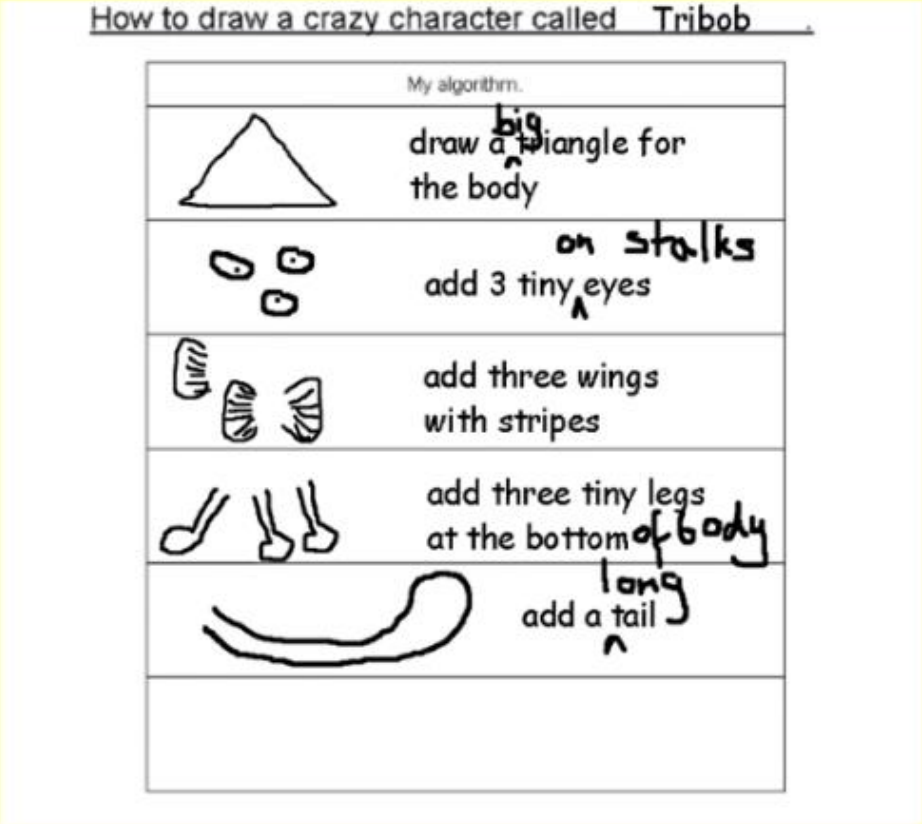

How to draw a crazy character called Tribob .

My algorithm.
draw a big triangle for the body
add 3 tiny eyes on stalks
add three wings with stripes
add three tiny legs at the bottom of body
add a long tail

What do you think an algorithm is?

When might we use an algorithm?

Click on the link to learn.

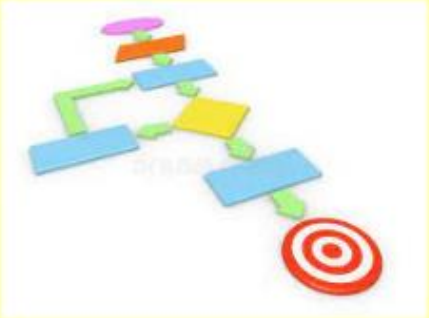

https://www.bbc.co.uk/bitesize/topics/z3tbwmn/articles/z3whpv4

28.3.22

I know what an algorithm is.

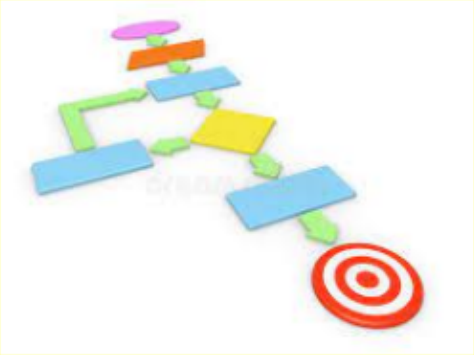

Let's have a go at drawing a monster.

Do you know how to draw it?

Why not?

We need detailed instrictions!

28.3.22

I know what an algorithm is.

Instructions need to be specific, detailed and in the correct order.

Let's try again using the instructions.

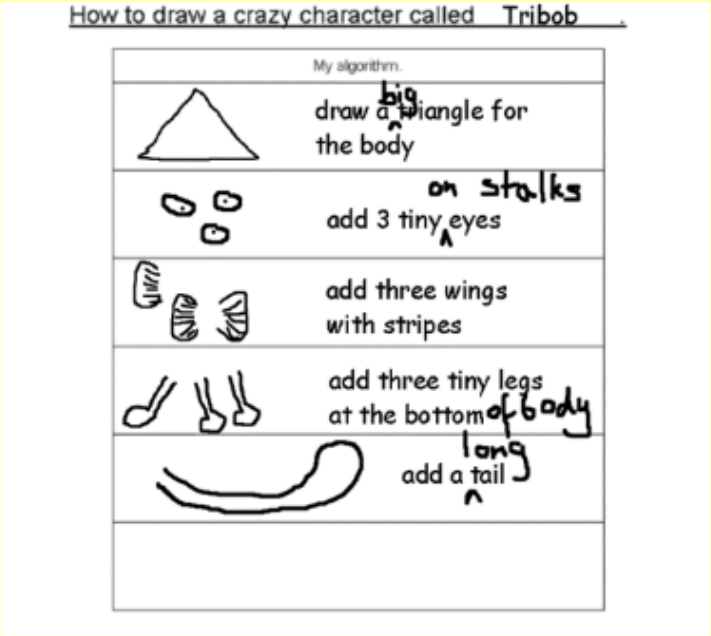

How to draw a crazy character called Tribob .

My algorithm.	
	draw a big triangle for the body
	add 3 tiny eyes on stalks
	add three wings with stripes
	add three tiny legs at the bottom of body
	add a long tail

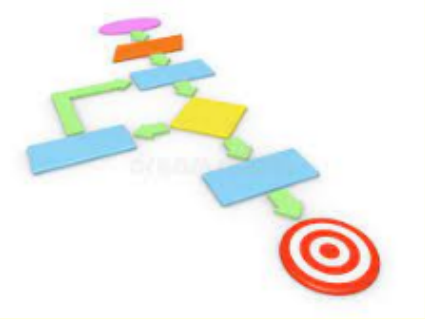

Do our monsters look the same now?