Wednesday 23rd March 2022

favourite

enough

suppose

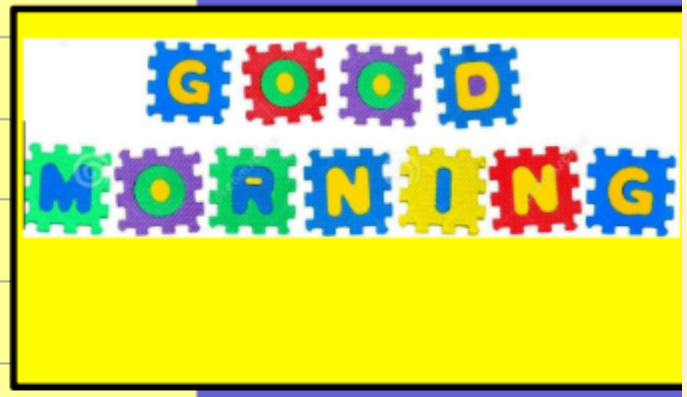

Frodo was courageous in his quest to destroy the ring of power.

WOTD

courageous

Wednesday 23rd March 2022

I can explore powerful verbs

Today we will:

- uplevel and learn new words for boring verbs
- write sentences

Key words

verb thesaurus

Wednesday 23rd March 2022

I can explore powerful verbs.

What Is a Verb?

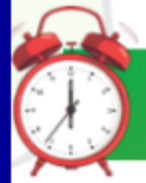

What is a **verb**?
Talk to your partner and see if you can define what a **verb** is.

A **verb** is a **doing, being or action word**.
Can you spot the **verbs** in these sentences?

The wolf **walked** into the woods.

He **followed** the path as he **strolled** towards the straw cottage.

When he reached the old, rickety door, he **tapped** it and **waited**.

Wednesday 23rd March 2022

I can explore powerful verbs.

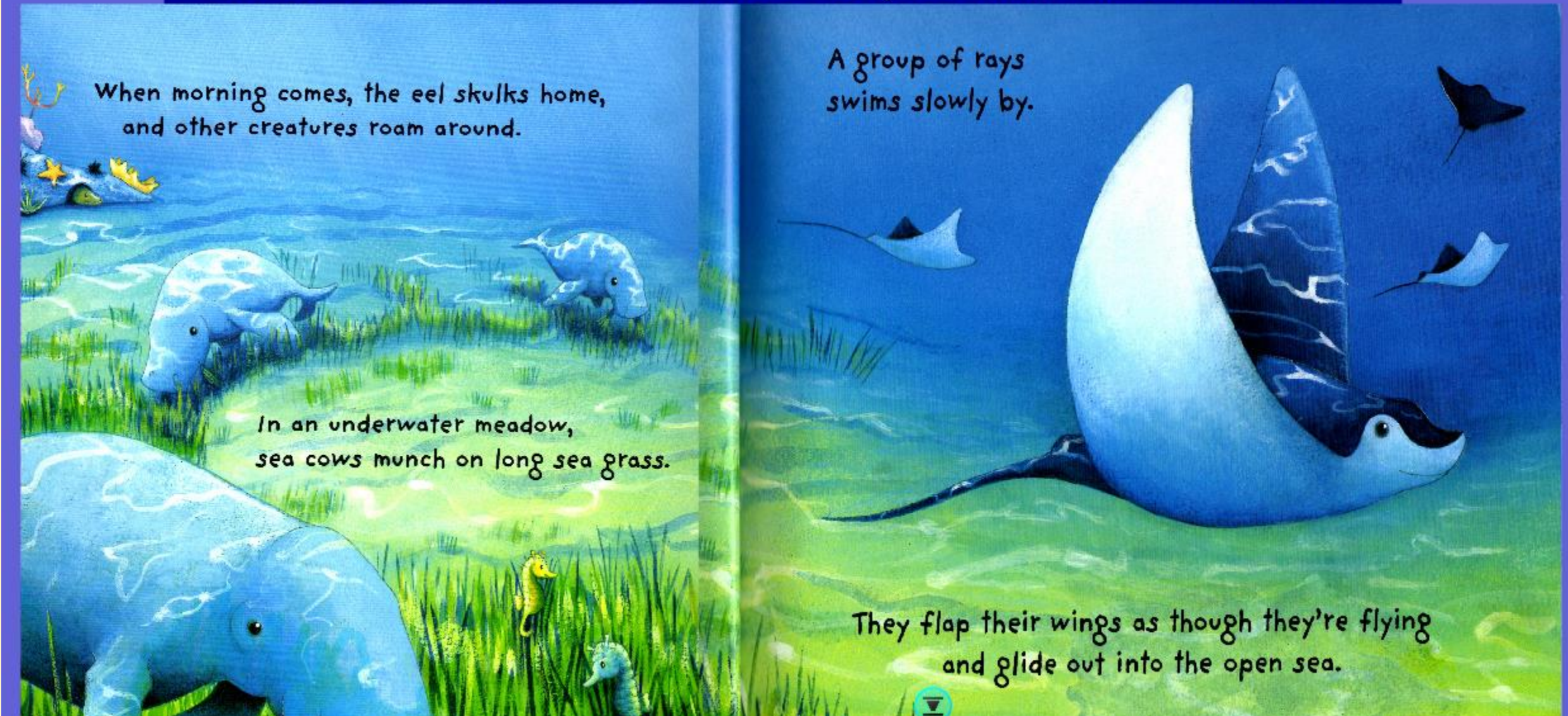

Which verbs are used? What do you think about them?

Wednesday 23rd March 2022

I can explore powerful verbs.

Boring Verbs

Some sentences contain verbs that are just a little boring!
They don't give lots of information about the action or make the text very exciting.

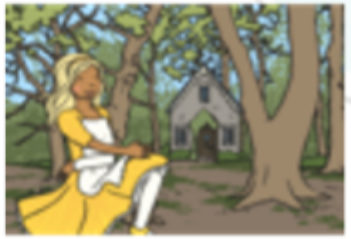

One day, Goldilocks **walked** through the forest.

Edit this sentence and replace 'walked' with a different, powerful verb which shows the action clearly and gives clues about how or why the action is taking place.

One day, Goldilocks **skipped** through the forest.

One day, Goldilocks **sauntered** through the forest.

One day, Goldilocks **meandered** through the forest.

Wednesday 23rd March 2022

I can explore powerful verbs.

walk	said	run	went	hit	looked

TASK 1: Wordburst these boring verbs and turn them into exciting verbs.

TASK 2: Under each word burst, write 2 sentencers using your favourite new verbs

e.g

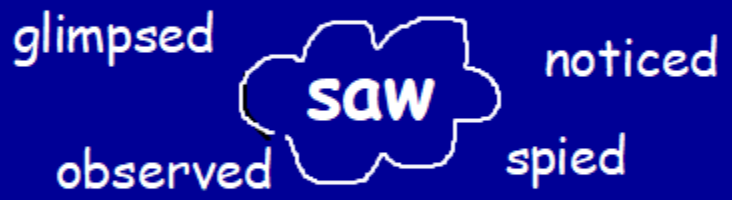

As I ran through the forest, I glimpsed a deer between the trees.

Starter for ten

Complete the additions

Complete the number sentences.

a) $\frac{3}{5} + \square = 1$

b) $\square + \frac{4}{10} = 1$

c) $\square = \frac{2}{7} + \frac{5}{7}$

d) $\frac{9}{9} = \square + \frac{5}{9}$

Watch the video to support your learning: https://vimeo.com/515772416

Unit fractions

1 Complete the sentences for each shape.

a)

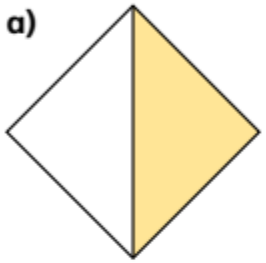

There are ☐ equal parts.

There is ☐ part shaded.

☐ is shaded.

b)

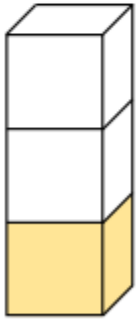

There are ☐ equal parts.

There is ☐ part shaded.

☐ is shaded.

2

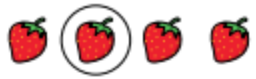

There are ☐ equal parts.

There is ☐ part circled.

☐ is circled.

3

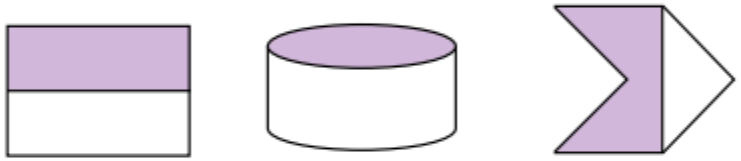

Tick the shape that has $\frac{1}{2}$ shaded.

☐ ☐ ☐

4 Tick the shape that has $\frac{1}{3}$ shaded.

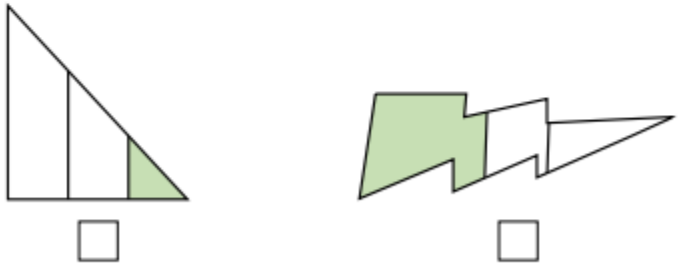

☐ ☐

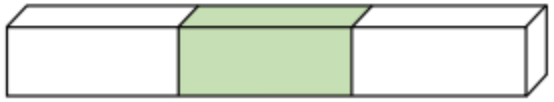

☐

5

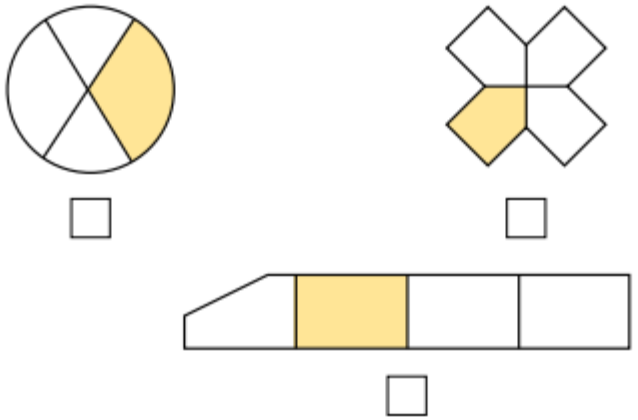

Tick the shapes that have $\frac{1}{4}$ shaded.

6

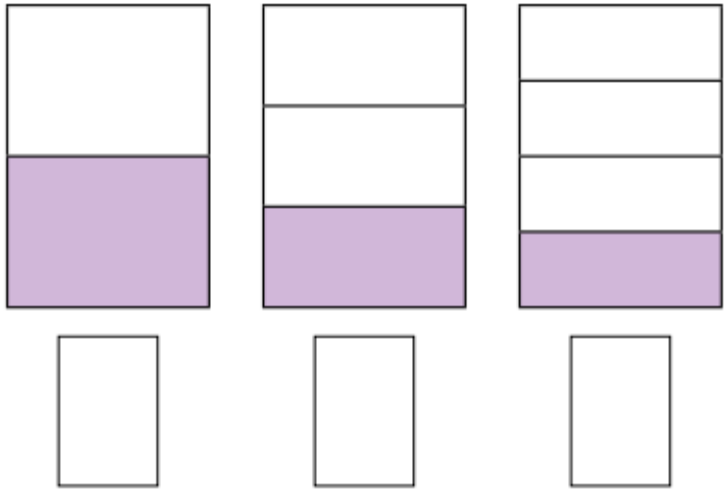

What fraction of each shape is shaded?

What is the same about the fractions?

What is different about them?

7 Here are some fractions.

$\frac{1}{2}$	$\frac{2}{3}$	$\frac{3}{4}$	$\frac{1}{4}$	$\frac{1}{3}$

Tick all the unit fractions.

Compare answers with a partner.

Can you think of any more unit fractions?

8

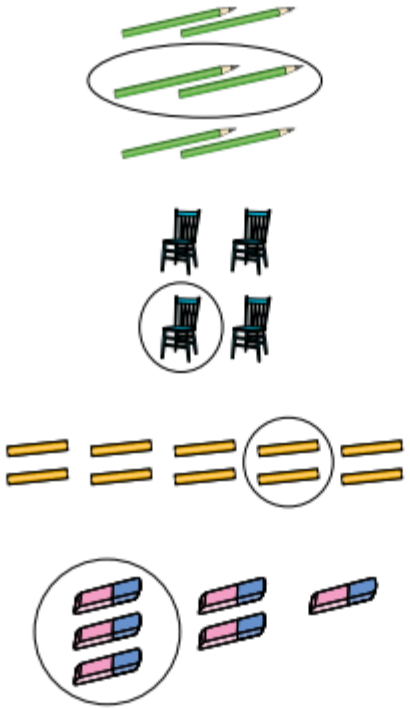

Match the objects to the unit fractions.

$\frac{1}{2}$

$\frac{1}{3}$

$\frac{1}{4}$

$\frac{1}{5}$

Wednesday 23th March 2022

I can name the body parts

El cuerpo	=	the body
La cabeza	=	the head
La boca	=	the mouth
La nariz	=	the nose
Los ojos	=	the eyes
Los pies	=	the feet
Las orejas	=	the ears
Las rodillas	=	the knees
El hombro	=	the shoulder

Wednesday 23th March 2022

I can name the body parts

Let's recap to sing
'Head, Shoulders, Knees and Toes'

Draw a picture of yourself and label the body parts using the correct spanish words