
Wednesday 9th March 2022

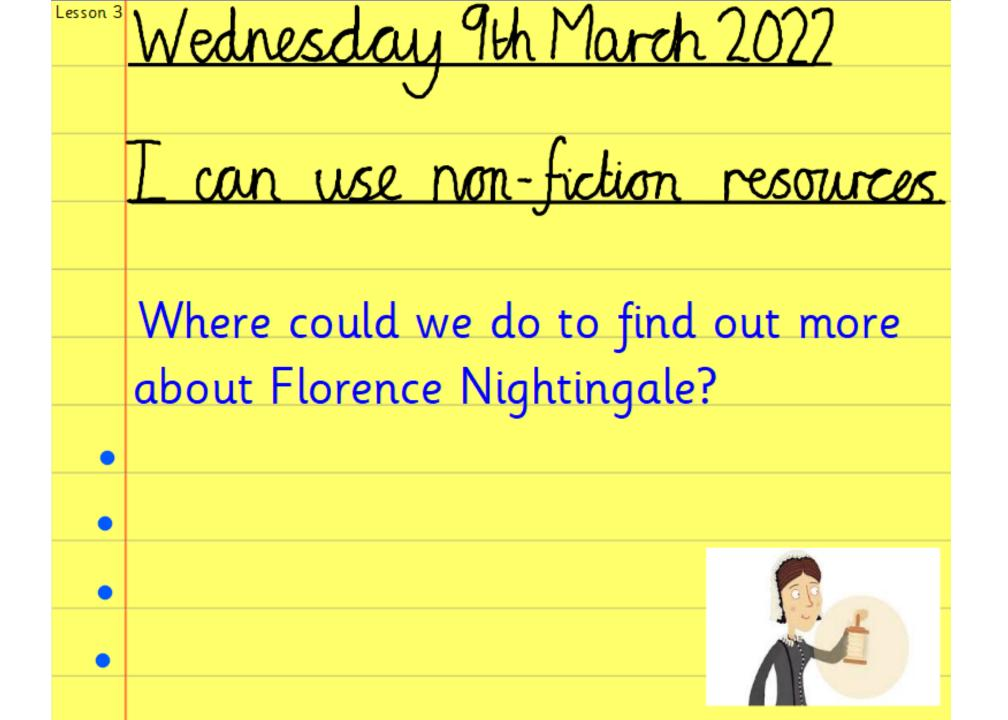


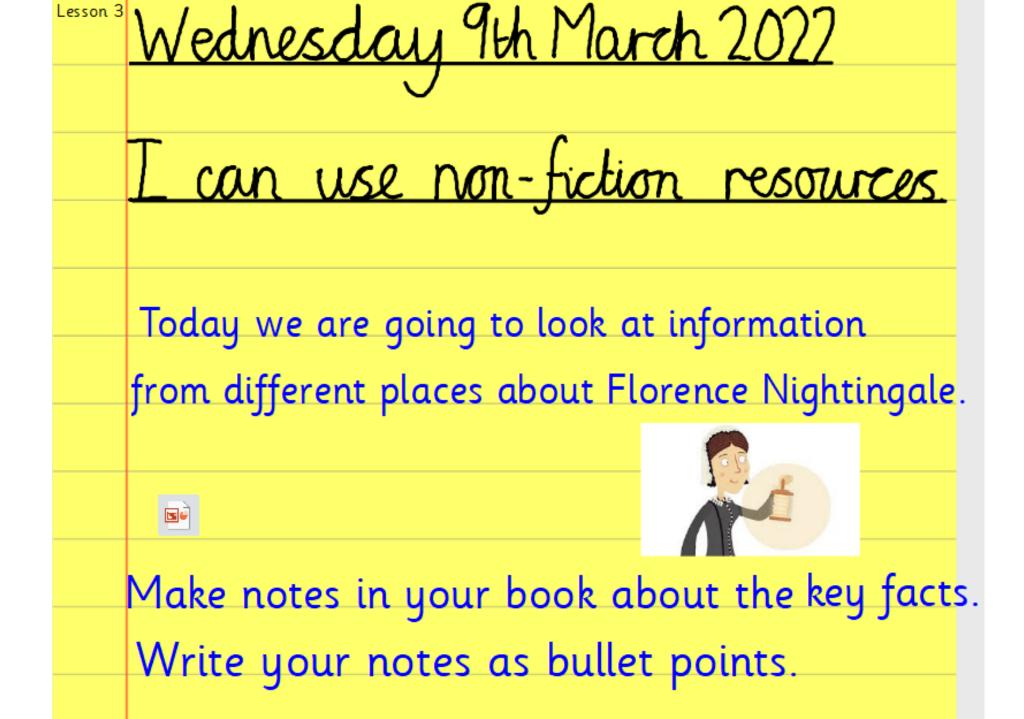
to Y2 Remote Learning

Literacy



Lesson 3	Wednesday 9th March 2022
	I can use non-fiction resources
	What facts can you remember about
	Florence Nightingale?
•	
•	
•	






Florence Nightingale

twink

Click a date to find out more about Florence Nightingale




Florence Nightingale was born on the 12th of May in 1820






• Florence felt God call her to serve him. She campaigned for better care in hospitals.





• Florence became a nurse.





• Florence was made superintendent at a medical centre for women in London.






• The Crimean War broke out.





• Florence went to Turkey to care for wounded soldiers.








• Florence was named 'Lady of the Lamp' as she cared for people through the night with a lamp in her hand.





• People gave lots of money to the Nightingale Fund for the training of nurses.





• The Crimean War ended.





• Florence returned to England as a heroine.






• The Nightingale Training School was opened.





• Queen Victoria awarded Florence the Royal Red Cross. Faith Chariti lope



• Florence became so ill she couldn't leave her bed.



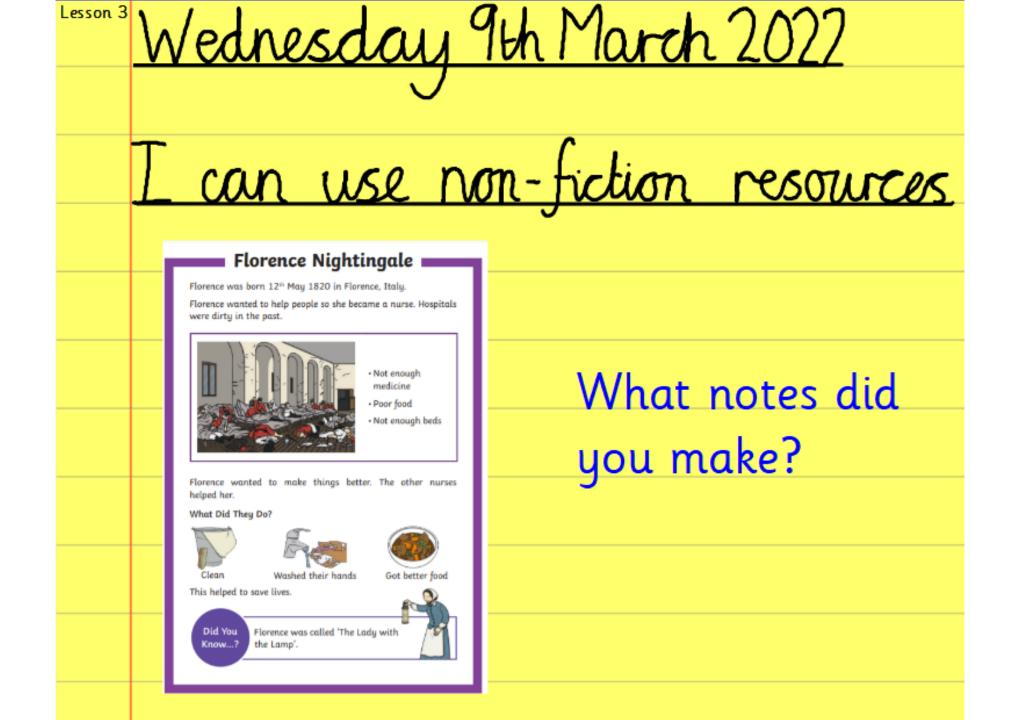
• Florence Nightingale died on the 13th of August.

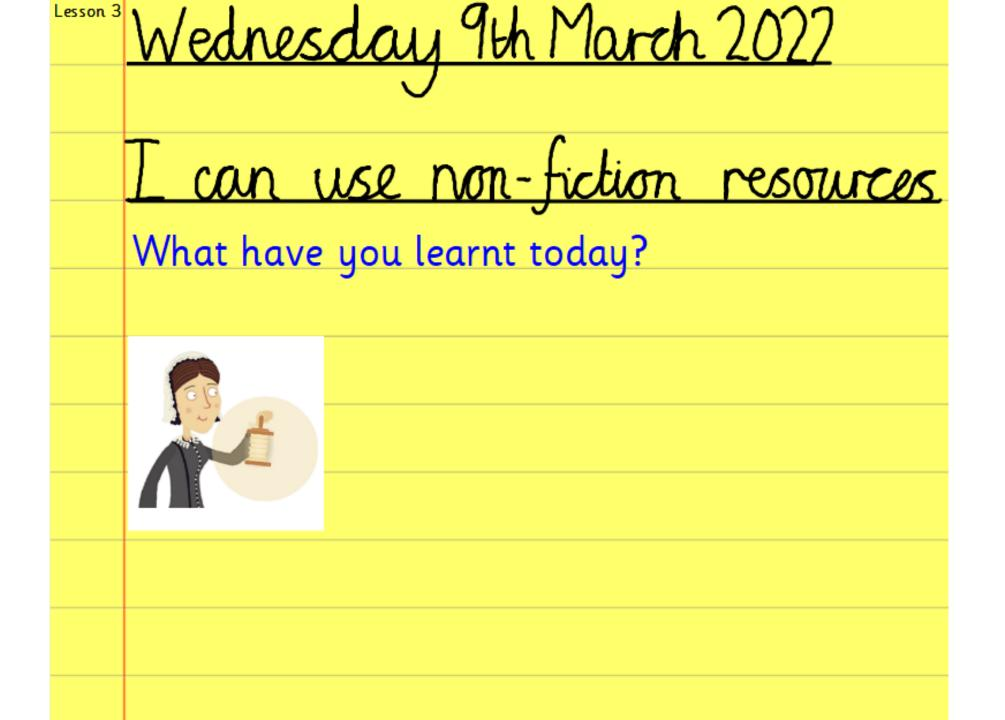






ednesday 9th March 2022 Lesson 3 can use non-fiction resources We are going to use another resource. https://www.bbc.co.uk/bitesize/topics/zns9nrd/ articles/znsct39 Write down the important pieces of information.



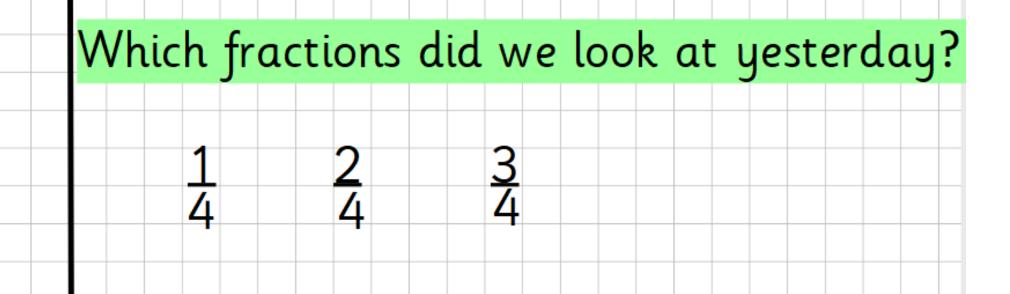


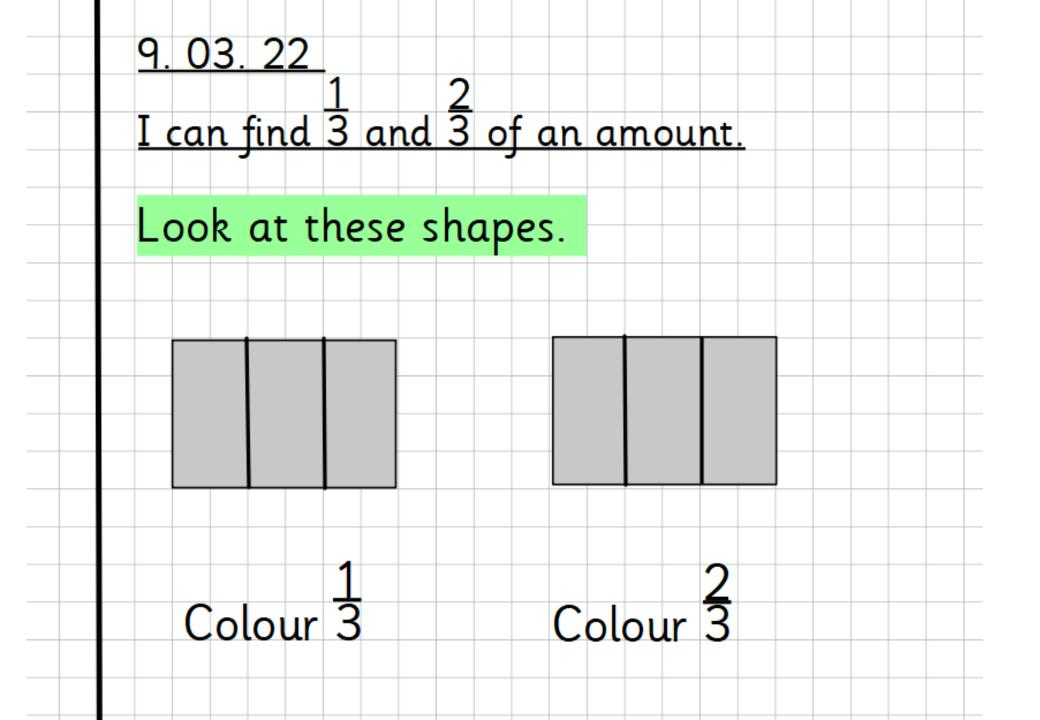
MATHS

9.03.22 <u>1</u>2 I can find 3 and 3 of an amount.

What is a fraction?

A fraction is an equal part of a whole.





9.03.22 <u>1</u><u>2</u> I can find 3 and 3 of an amount.

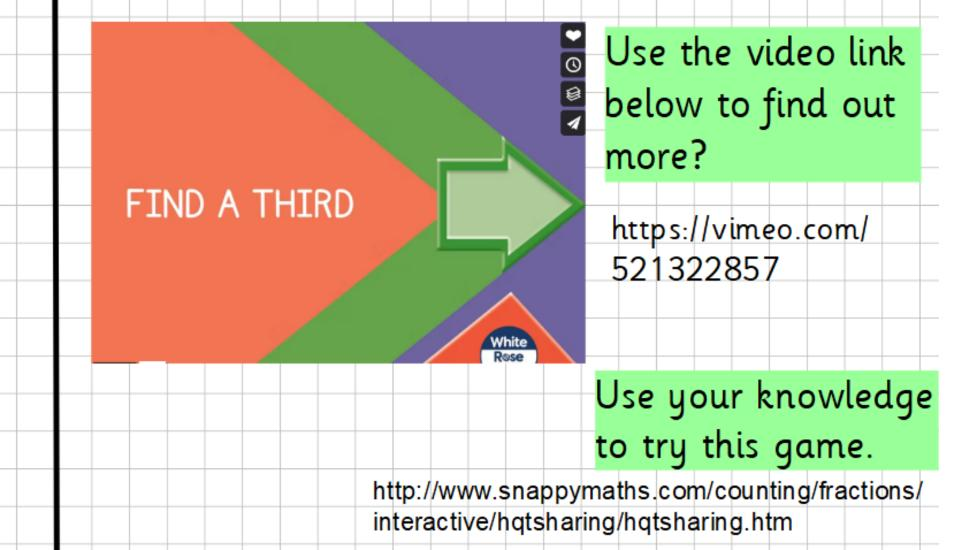
Think - How can you work this out?

3 of 9 =

Can you now work this out?

 $\frac{2}{3}$ of 9 =

9.03.22 <u>1</u>2 <u>I can find 3 and 3 of an amount.</u>



Find a third

3 children are sharing a bar of chocolate.

The chocolate is split into 6 equal parts.



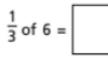
Rose Maths

- a) Draw lines to share the chocolate equally.
- b) Complete the sentences.

The whole chocolate bar is split into equal parts.

Each child gets

parts each.




c) Complete the bar model and number sentence.



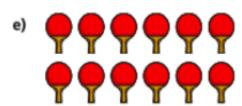
2 Circle $\frac{1}{3}$ of each group of items.

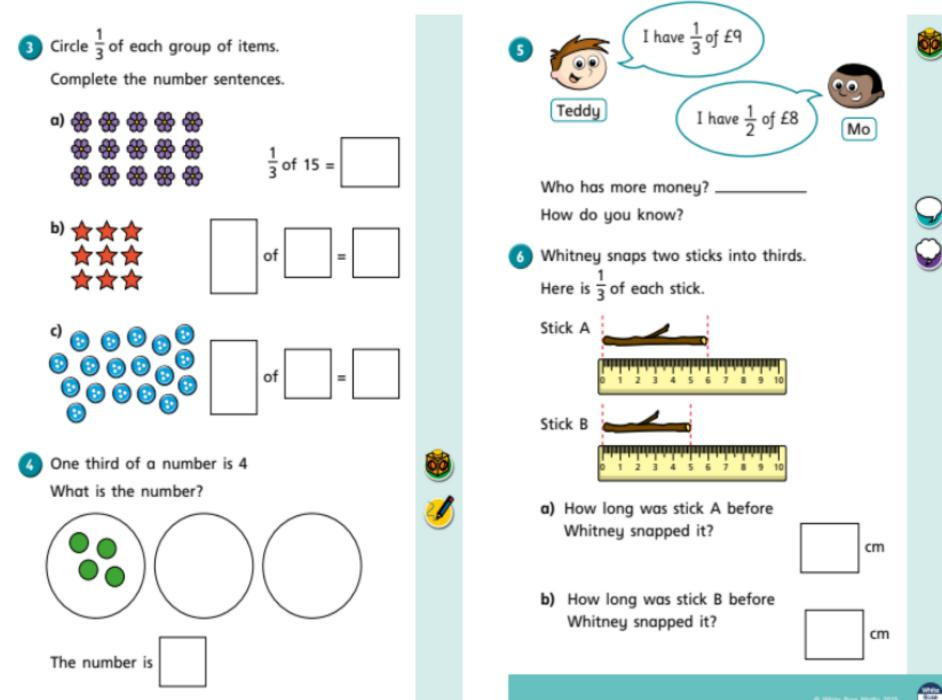




° 🜔 🜔 🚫 🚫 🔘 🔘

d) **~ ~ ~ ~**









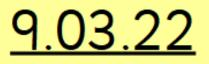
Handwriting











<u>I know some Muslim stories.</u>


Listen to these two stories

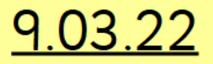
https://www.bbc.co.uk/bitesize/clips/z9tqb82

The story of The prophet and the Ants



The story of the Crying Camel





<u>I know some Muslim stories.</u>

What is the message to Muslims in these stories?



How do these stories help Muslims?

