Tuesday 1st March 2022

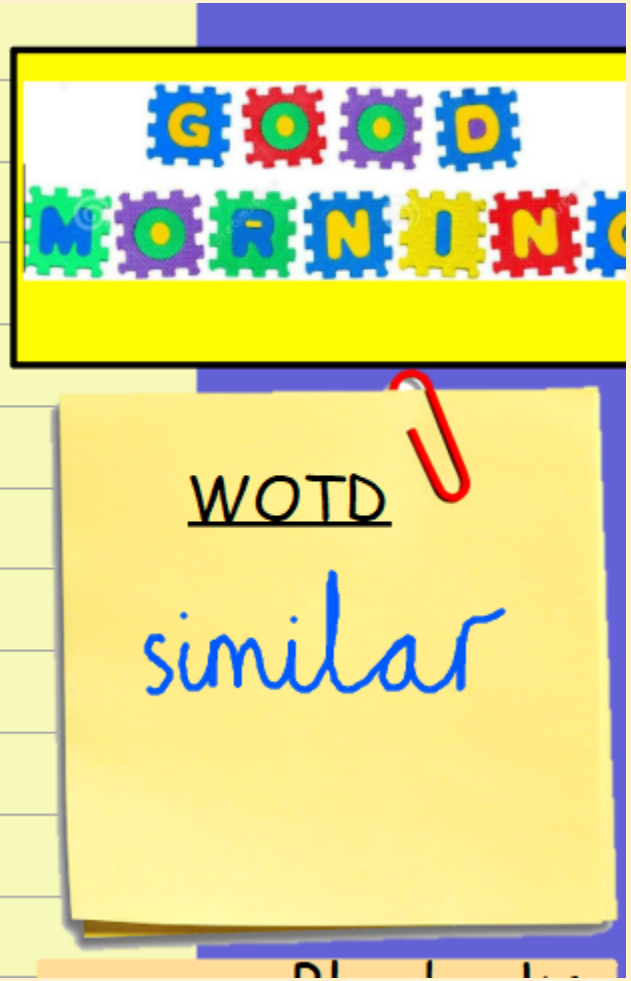

decide

opposite

perhaps

The siblings looked similar to one another.

Can you write your own sentences using the spelling words?

I can write using argumentative language

Today we will:

- Discuss what we think the image is
- Convince others of our opinions

Key words

fact **opinion** **arugmentative**

persuasion

Tuesday 1st March 2022

I can write using argumentative language.

Let's view the next page...

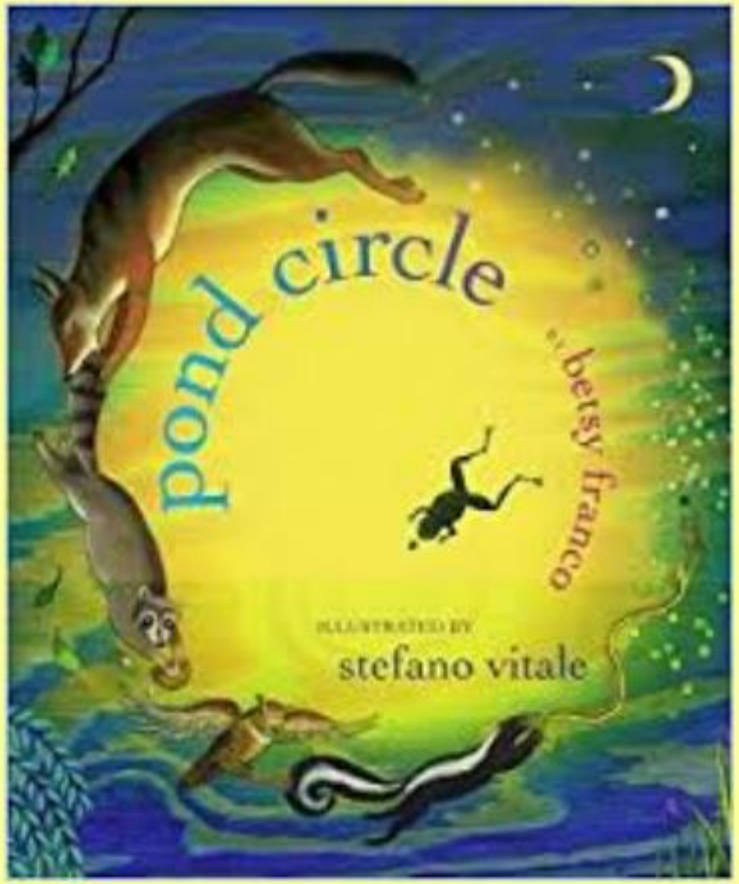

Tuesday 1st March 2022

I can write using argumentative language.

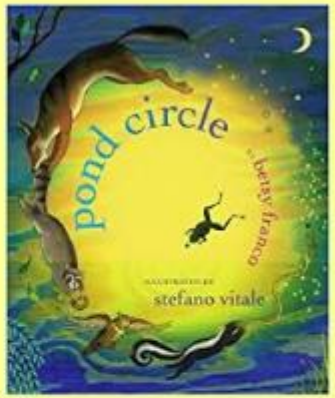

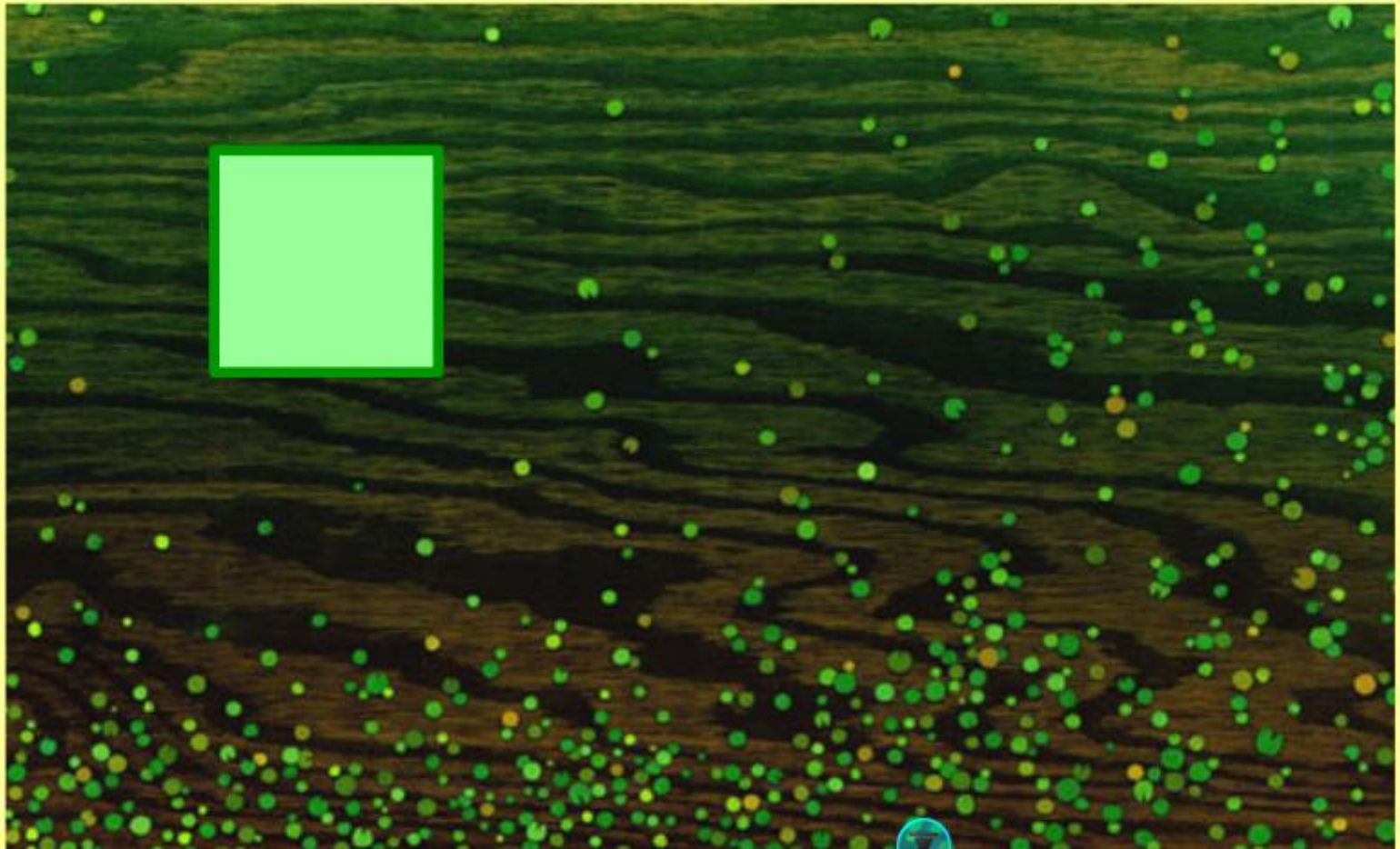

What do you think is shown in this picture?

How can you support your point of view?

Tuesday 1st March 2022

I can write using argumentative language.

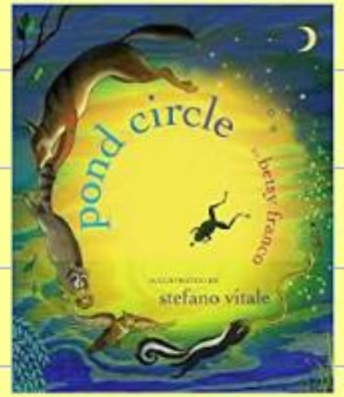

Using argumentative language:

Making your point

Firstly, secondly, thirdly...

Furthermore...

In addition...

Also...

Finally...

Likewise...

Besides...

Again...

Moreover...

Similarly...

Surely...

Certainly...

Specifically...

Details

For example...

In fact...

For instance...

As evidence...

In support of this...

Endings

For these reasons...

As you can see...

In other words...

On the whole...

In short...

Without a doubt...

In brief...

Undoubtedly...

Tuesday 1st March 2022

I can write using argumentative language.

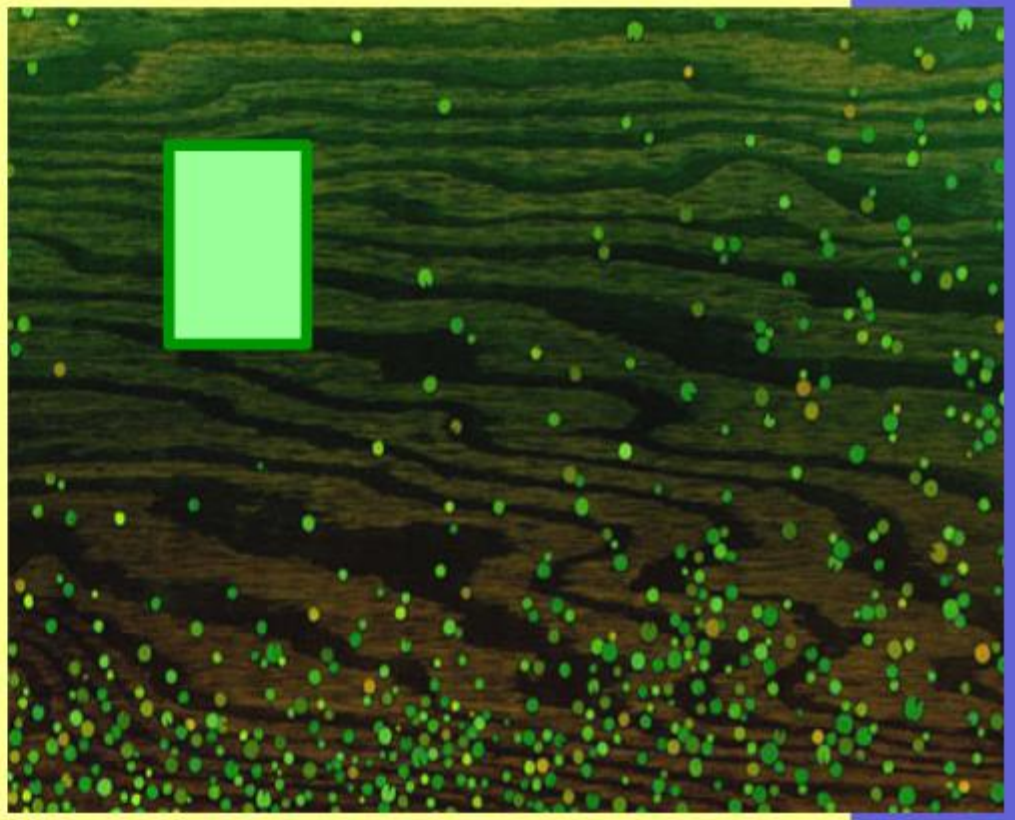

What do you think is shown in the picture?

Use the language on your table to help you write argumentatively.

You must give reasons to support your point of view!

0 1. 0 3. 2 2

I can compare length

Starter for ten

What is the difference between the largest and smallest lengths?

1 2 2cm

2 0 5cm

1m

1 0 8cm

5 7cm

5m

Remember to spend 10 minutes on times table rock stars

Use the video found here to support your learning: https://vimeo.com/506146737

Compare lengths

1 Write <, > or = to compare the lengths.

a) 60 mm ◯ 6 cm **c)** 5 cm ◯ 45 mm

b) 1 m 50 cm ◯ 115 cm **d)** 100 mm ◯ 1 m

How did you work this out?

2 Eva, Mo, Alex and Dexter have each built a tower.

Use the table to complete the sentences.

Child	Height of tower
Eva	1 m 5 cm
Mo	135 cm
Alex	1 m 45 cm
Dexter	1 m 25 cm

a) _____'s tower is the tallest.

b) _____'s tower is the shortest.

c) Mo's tower is _____ than Dexter's.

d) Eva's tower is _____ than Alex's.

3 Write the following lengths in order from shortest to longest.

160 cm	950 mm	1m 50 mm	200 cm	1 m 25 cm

shortest ... longest

4

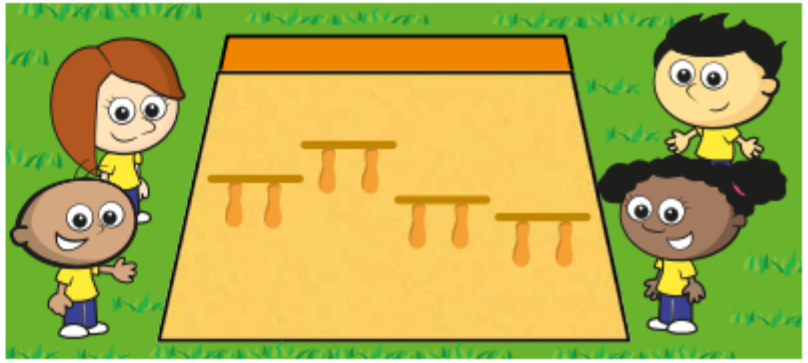

Jack, Tommy, Rosie and Whitney have a jumping competition.

Here are the results.

Jack	Tommy	Rosie	Whitney
870 mm	105 cm	1 m and 30 mm	1 m and 10 cm

The person who jumped the furthest wins the competition.

Put the children in order from 1st to 4th place.

1st _____ 2nd _____ 3rd _____ 4th _____

© White Rose Maths 2019

Measure your family members instead!

5 Measure the height of four of your classmates.

Measure their foot length and then complete the table.

Name	Height in cm	Foot length in cm

What have you found? Do taller people have longer feet?

6 Measure the height of four of your classmates.

Measure how far they can jump and then complete the table.

Name	Height in cm	Jump length in cm

Talk about what your results show.

Can taller people jump further?

7

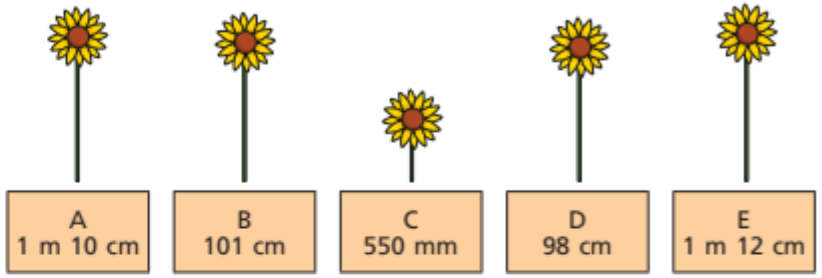

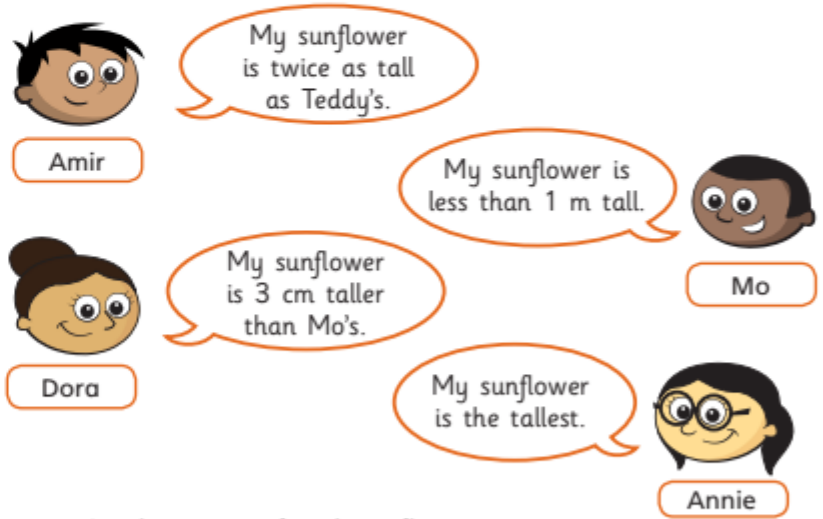

Teddy, Mo, Amir, Dora and Annie have each grown a sunflower.

Use the clues below to work out which sunflower belongs to which child.

Write the owner of each sunflower.

sunflower A: _____ sunflower D: _____

sunflower B: _____ sunflower E: _____

sunflower C: _____

Tuesday 1st March 2022

I understand how the Vikings arrived in Britain.

THE VIKING REPORT

Horrible Histories The Viking Report
https://www.youtube.com/watch?v=2MAZzSow5Uc

https://www.bbc.co.uk/bitesize/topics/ztyr9j6/articles/zjcxwty

Tuesday 1st March 2022

I understand how the Vikings arrived in Britain.

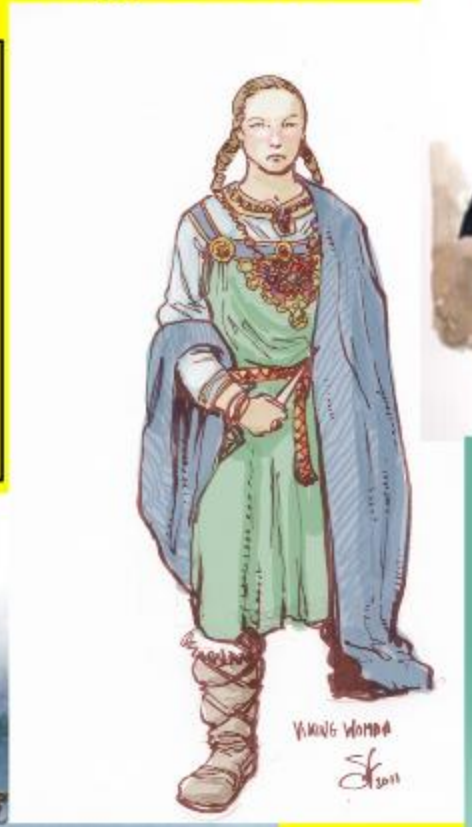

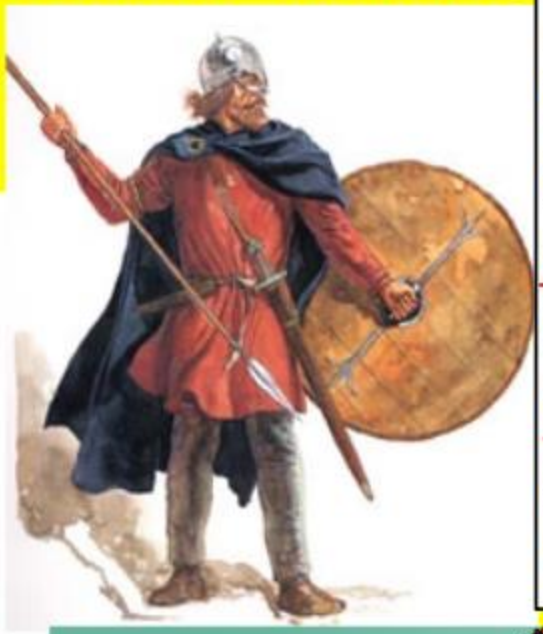

Create a poster or fact sheet explaining who the Vikings are.

Scandinavia
Norway
Sweden
Denmark
AD 700 - 1100

Possible subheadings:

Where did the Vikings come from?

Why did the Vikings come?

How did the Vikings get here?

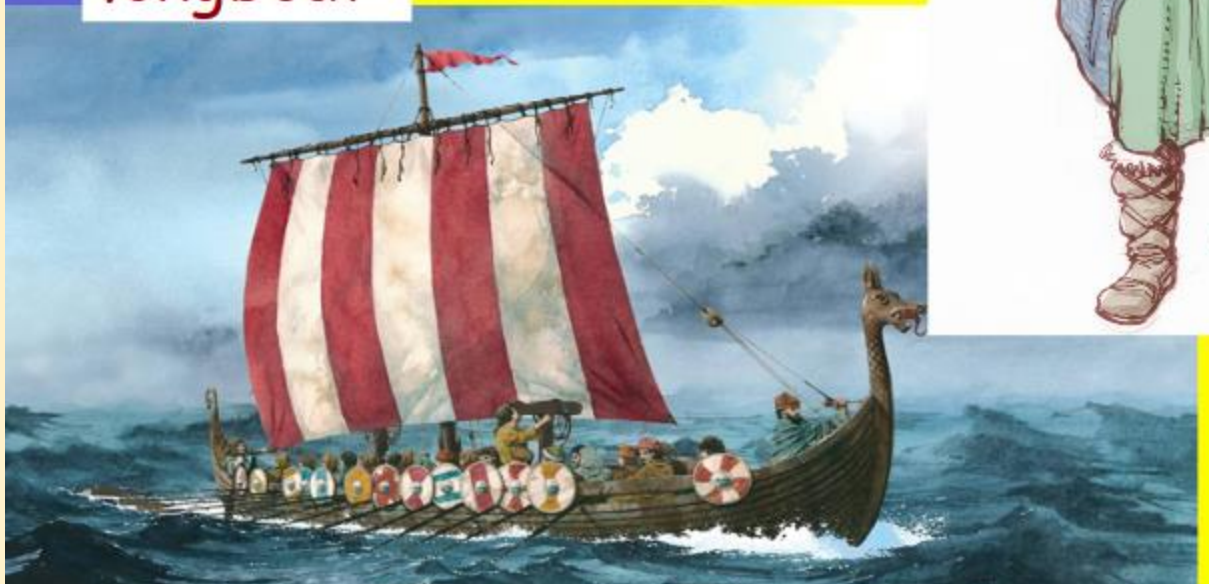

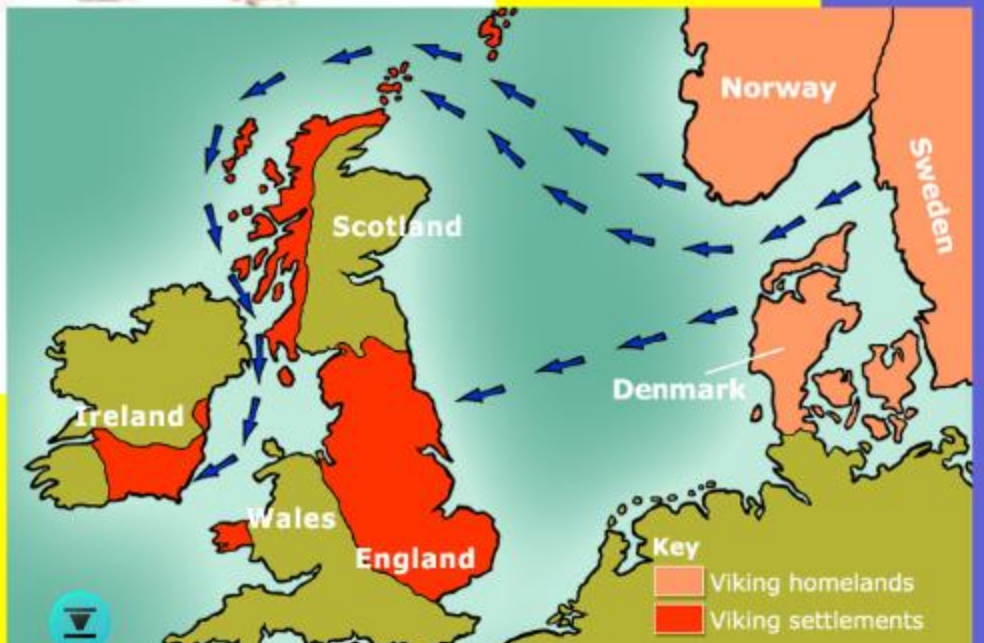

longboat