Friday 18th February 2022

I can edit my writing

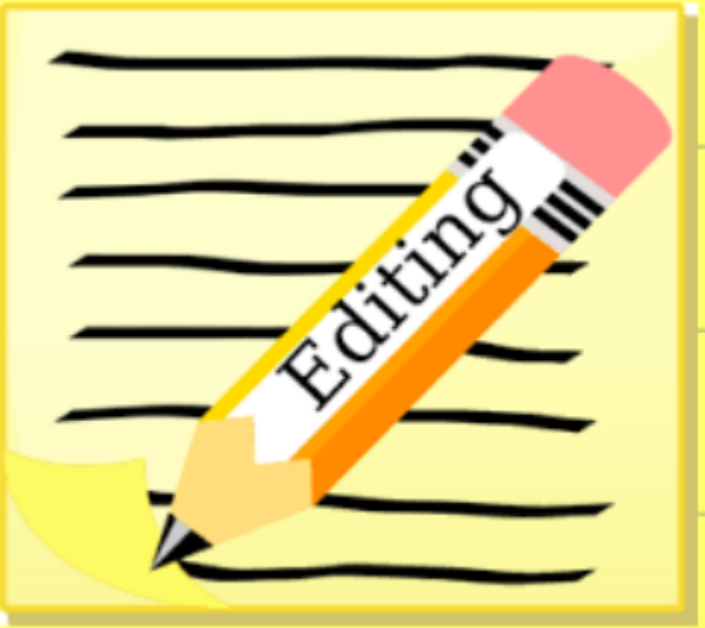

Copy the date and learning objective.

Friday 18th February 2022

I can edit my writing

When we edit our writing what do we look for?

Friday 18th February 2022

I can edit my writing

Finger spaces

Capital letters

Full stops

Spellings

Does it make sense?

Friday 18th February 2022

Copy sentences fixing the errors.

the small, glittery fis swam silentlythrough the bright, shimmeringwaterlooking for some delicious food

the fish's body is covered in bright bloo scales and he floatscarefullybetween the bumpy coral.

Friday 18th February 2022

Copy sentences fixing the errors.

thebrightcolourful coral covers the ocean floor.

Nearby predators like sharks past swimming

18. 2. 22

MATHS
10:45 - 11:45

Write the questions on the next slides and use your maths skills to find the answers.

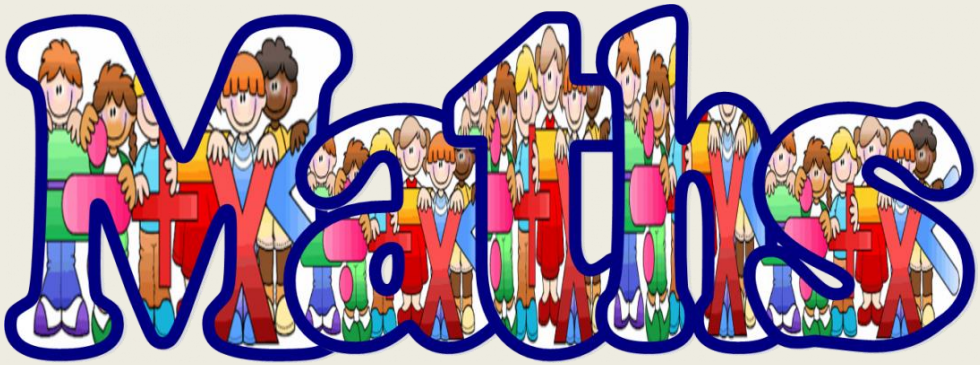

1) Use $<$, $>$ or $=$ to compare the number sentences.

$$5 + 6 \quad \bigcirc \quad 6 + 5$$

2)

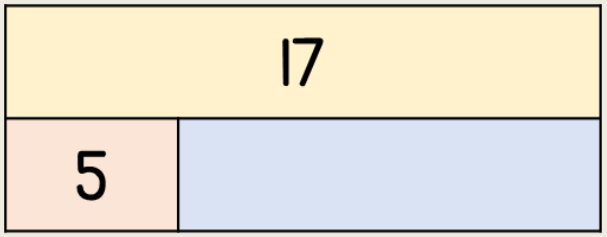

Complete the bar model.

3) Add together 7 and 6

4)

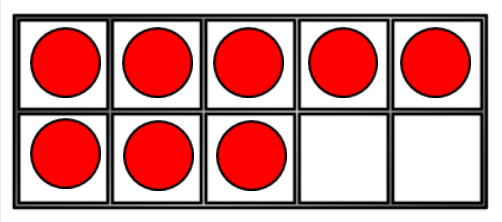

What number is shown?

1) What number comes next?

41	42	43	44	

2) There are 12 red and green apples altogether.
8 are red. How many are green?

3)

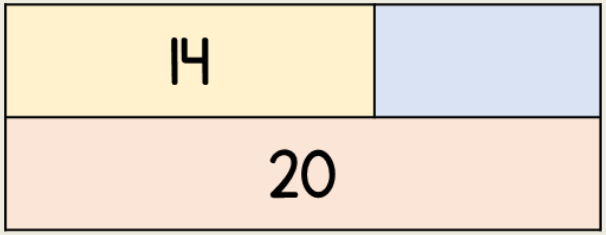

Complete the bar model.

4) What is 2 + 8?

1)

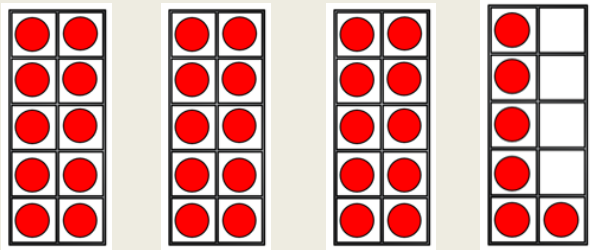

What number is shown on ten frames?

2)

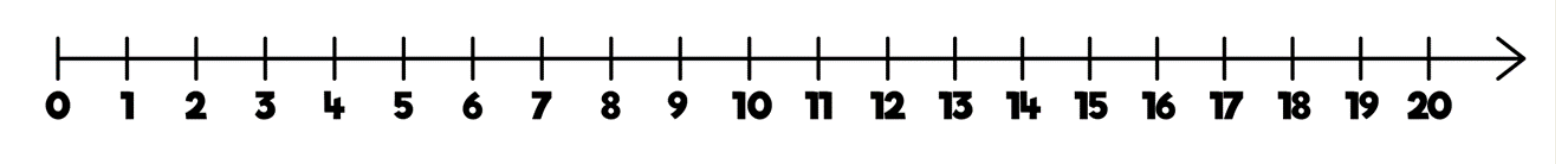

What is 14 – 5?

3) Write fourteen in numerals.

4) What is one more than 7?

1) Complete the sentence.

25 has _____ tens and _____ ones.

2)

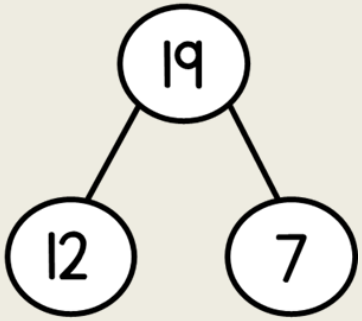

Write an addition and a subtraction shown by the part-whole model.

3) Write down a number less than 12

4)

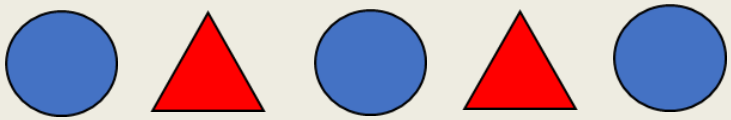

What shape comes next?

ICT
1:30-2:00

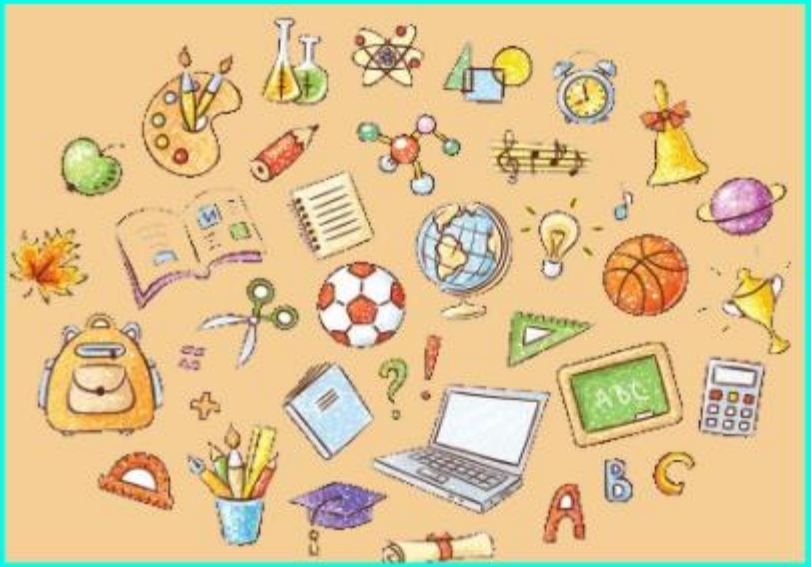

18.2.22

I can create computer art.

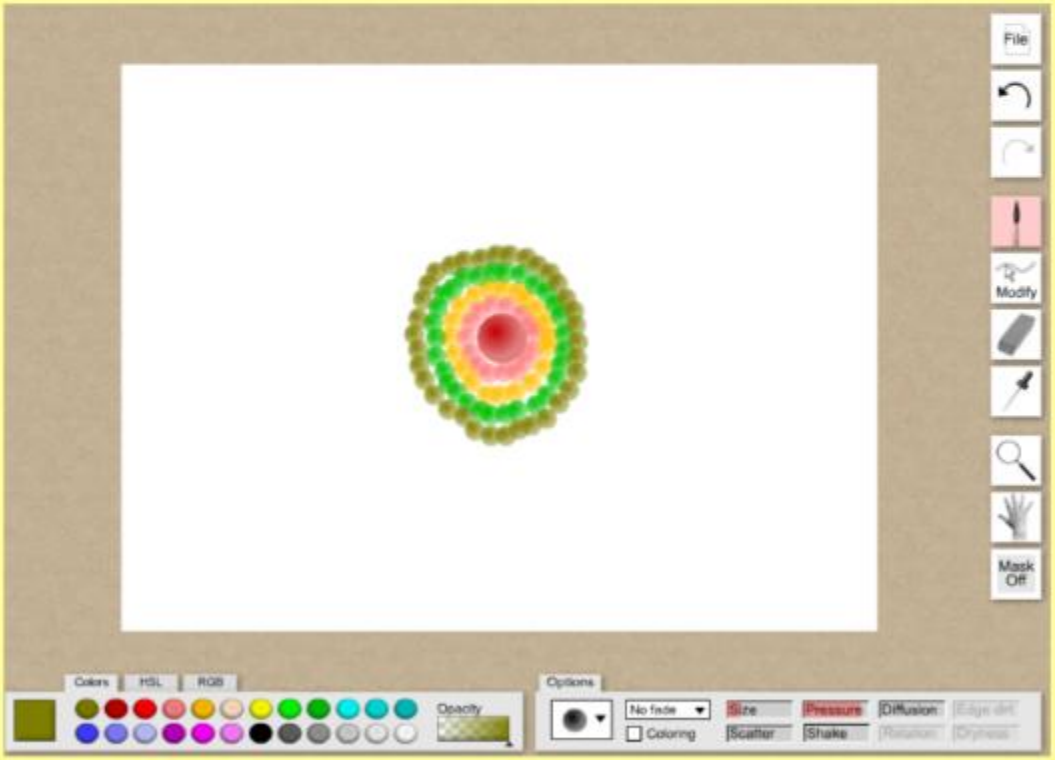

Can you create your own circular aboriginal art using a computer art program such as Paint?