Wednesday 16th February 2022

- possess
- possession
- mention

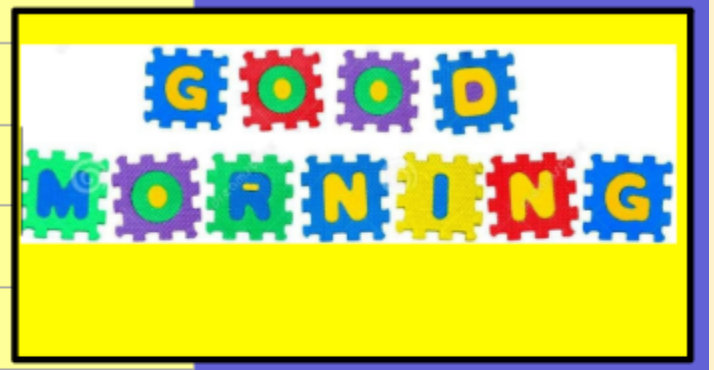

The king was held in high esteem by his subjects.

WOTD

esteem

Can you write your own sentences using the spelling words?

Wednesday 16th February 2022

I know the features of a letter

Today we will:

- Learn how to set a letter out
- Learn what a letter needs to contain

Key words

letter **post** **delivery** **friend**

Why do we write letters?

Do you have any letters at home that you could look at?

If so, have a read and see if you notice any similar features.

Why were they written?

Wednesday 16th February 2022
I know the features of a letter

How to write a letter...

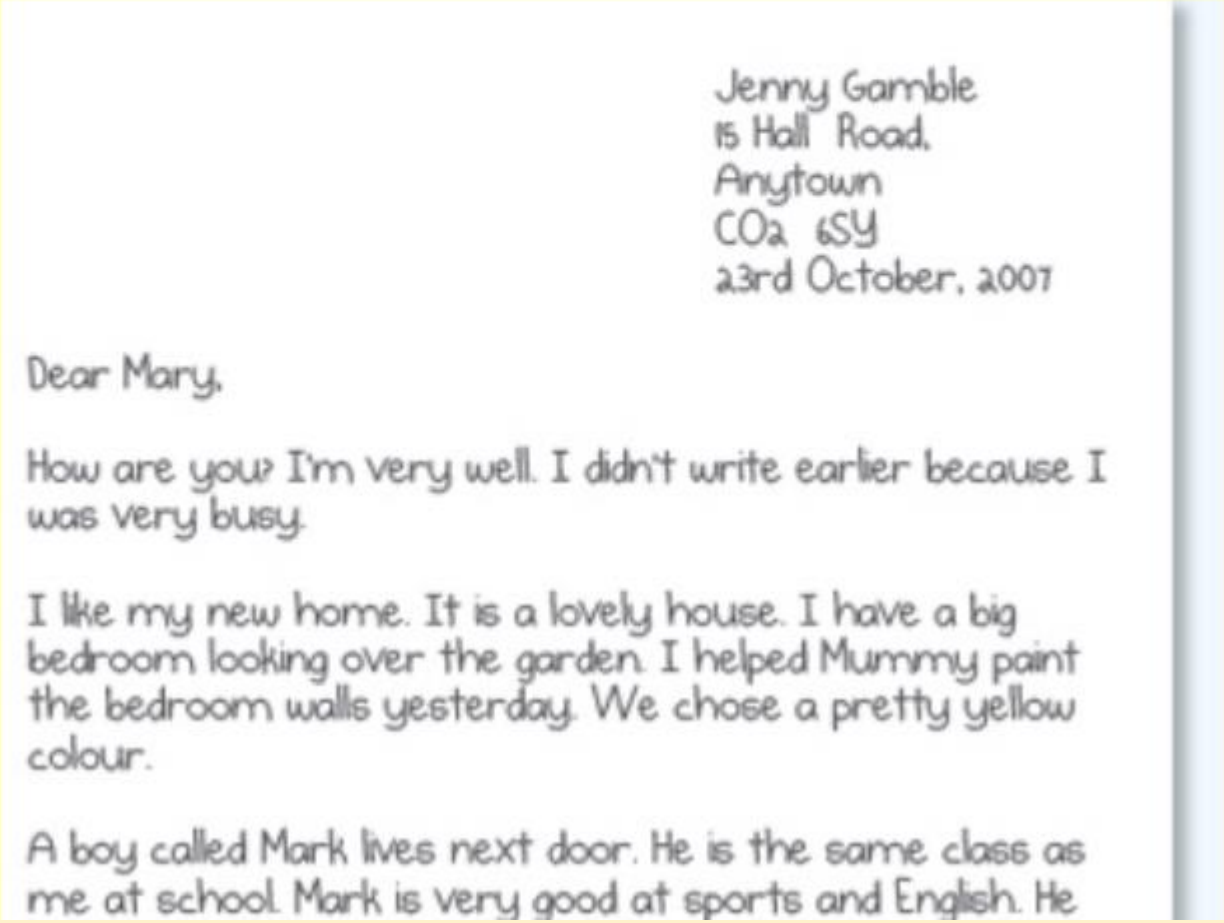

Dear or **To** on a new line
Make sure you put a comma after the persons name.

First paragraph needs to say WHY you are writing the letter

Jenny Gamble
15 Hall Road,
Anytown
CO2 6SY
23rd October, 2007

Dear Mary,

How are you? I'm very well. I didn't write earlier because I was very busy.

I like my new home. It is a lovely house. I have a big bedroom looking over the garden. I helped Mummy paint the bedroom walls yesterday. We chose a pretty yellow colour.

A boy called Mark lives next door. He is the same class as me at school. Mark is very good at sports and English. He

Address on this side
Make sure you leave enough space for each line!
Date underneath

Wednesday 16th February 2022

I know the features of a letter

Write a letter inviting someone to your new home

34 High Street
Streetly
B74 5GT

16th February 2022

Dear Marvin,

How have you been? I was wondering if your would like to come and see my new house .....

You also need to say who it is **from**

Remember your address and the date.

16.02.2022

I can measure in metres

Starter for ten

Use written methods to calculate the answers

200 = 134 + ___

100 - ___ = 23

100 + 50 = 98 + ___

Remember to spend 10 minutes on times table rock stars

Use the video found here to support your learning: https://vimeo.com/504466031

If you don’t have a metre ruler or tape measure at home, you could use a normal 30cm ruler. You will just have to add lengths up e.g 30 + 30 + 12 = 72cm

Measure length (m)

1 Look around your classroom.

Choose 10 objects.

a) Estimate which objects are longer than 1 metre and which are shorter than 1 metre.

b) Draw each object in the correct part of the table.

Longer than 1 metre	Shorter than 1 metre

c) Use a metre ruler to measure your objects.

Did you put them in the correct column?

d) Which object is closest to 1 metre long?

_____

2

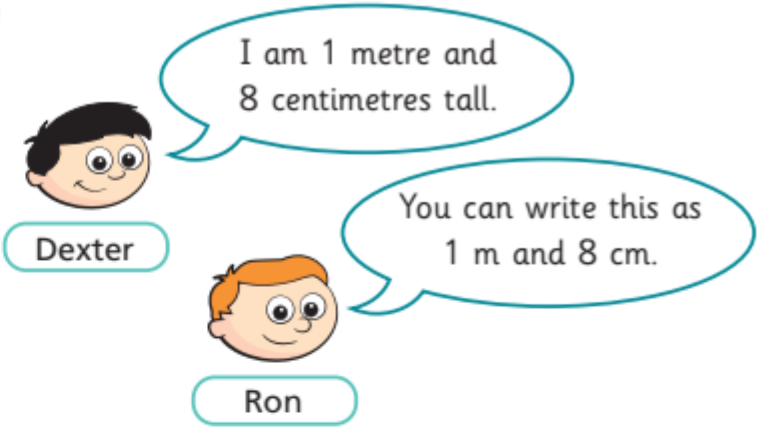

Do you agree with Ron? _____

Talk about it with a partner.

Complete the sentences.

a) Dexter is 1 _____ and 8 _____ tall.

b) Dani is 1 metre and 21 centimetres tall.

Dani is [ ] m and [ ] cm tall.

c) Scott is 1 metre and 11 centimetres tall.

Scott is [ ] and [ ] tall.

© White Rose Maths 2019

3

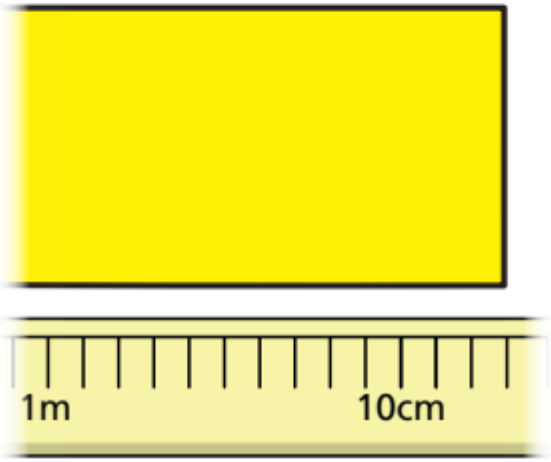

Class 2 are measuring poster paper for an art lesson.

Nijah puts the paper next to a 2-metre stick.

How long is the poster paper?

☐ m and ☐ cm

4 Measure the longest side of your classroom and complete the sentence.

My classroom is ☐ and ☐ long.

5

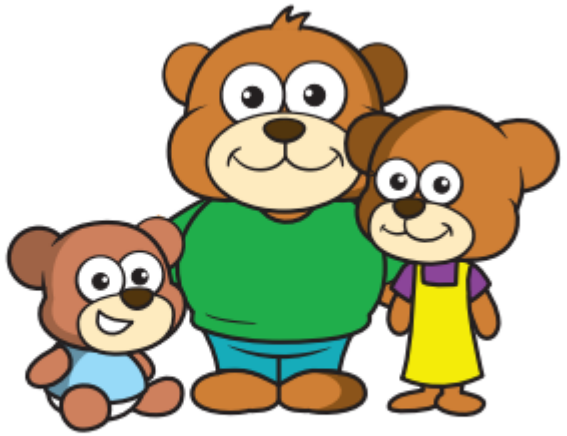

Daddy Bear is 2 metres tall.

Baby Bear is half as tall as Daddy Bear.

a) How tall is Baby Bear? ☐ m

b) Mummy Bear is taller than Baby Bear, but shorter than Daddy Bear.

How tall could Mummy Bear be?

Mummy Bear could be ☐ and ☐ tall.

Compare answers with a partner.

Wednesday 16th February 2022

Miércoles 16 de Febrero de 2022

I can show what I have learned

What have we learnt about musical instruments in Spanish?

Let's have a look...

Wednesday 16th February 2022

Miércoles 16 de Febrero de 2022

I can show what I have learned

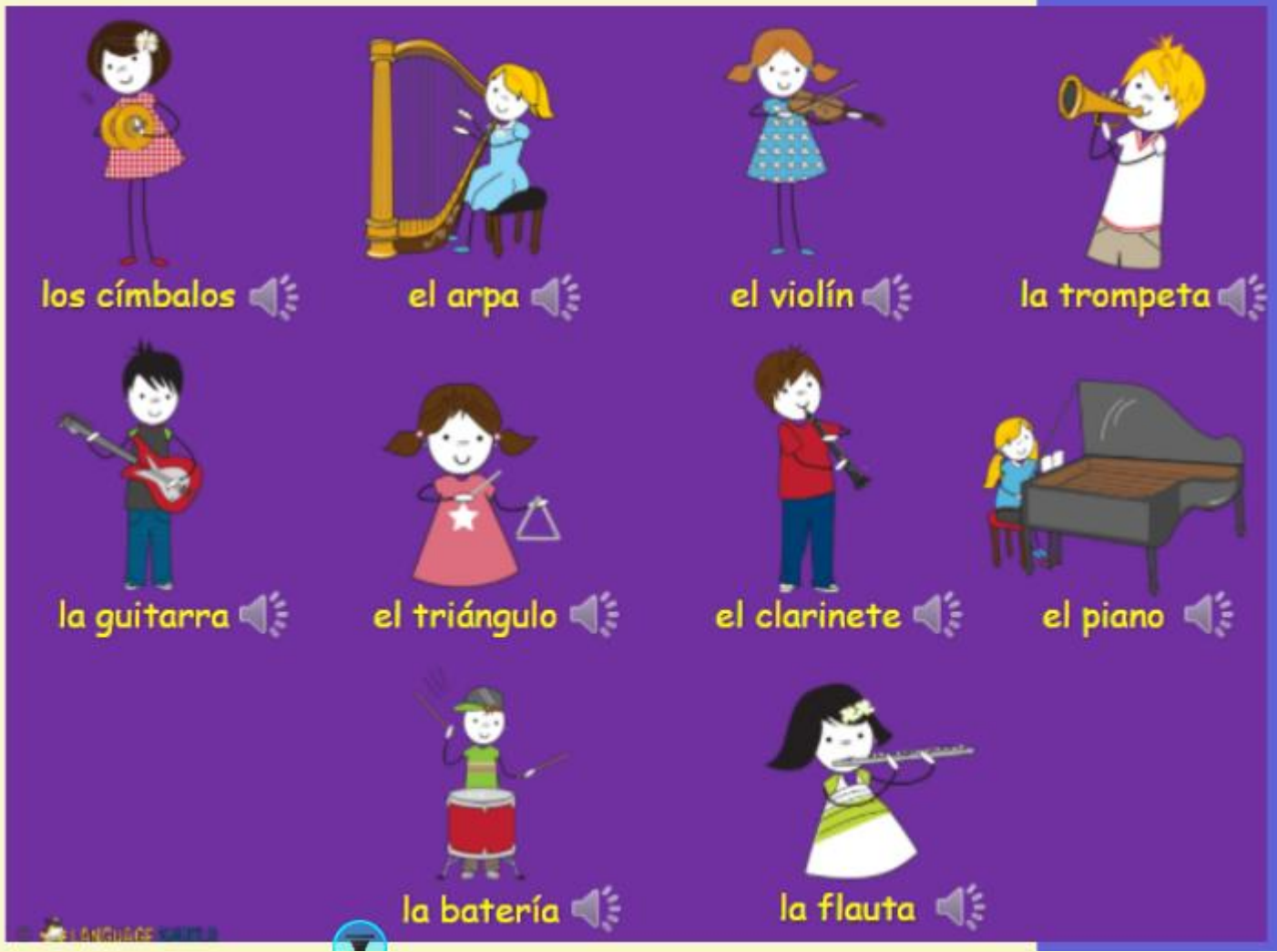

toco

What does this mean?

Create a fact page to teach your family the different musical instruments in Spanish.

Teach them ‘toco’ (I play) and get them to see if they can correctly guess what you are saying.