Tuesday 8th February 2022

minute

grammar

appear

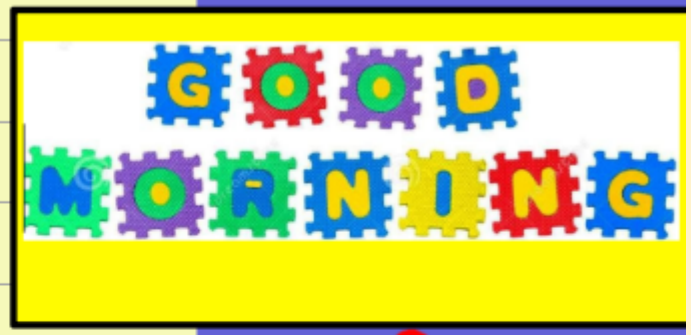

The obnoxious child rudely corrected the accidental grammar mistake.

WOTD

obnoxious

Can you write your own sentences using the spelling words?

Tuesday 8th February 2022

I can use personification in my writing

Today we will:

- read our new book
- learn what personification is

Key words

personification **feelings** **emotions**

I can use personification in my writing.

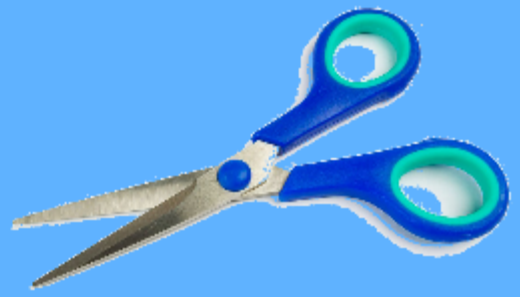

These are my scissors:

I'm going to personify them.

Gracefully, the scissors danced through the paper.

Personification is where you give something, which is not human, human qualities.

I can use personification in my writing.

Choose an object from somewhere in the room to personify.

Use your imagination. How could you use human qualities to describe what the object is doing?

How are they doing it? Can you add adverbs or feelings?

I can use personification in my writing.

Can we add more detail with a subordinate clause?

Remember, subordinate clauses add more info to a sentence

Violently, the tree shook its branches **as it was angry**.

Since the rubber had not been used for ages, it sulked at the bottom of the tray.

The ruler, **which was tall and straight**, felt sad.

Unfortunately, the pencil sharper, **who was rather naughty**, devoured the pencil.

Tuesday 8th February 2022

I can use personification in my writing.

Write sentences about different objects, bringing them to life.

MUST: Write in full sentences with neat handwriting, full stops and capital letters.

SHOULD: Use interesting verbs and adverbs to say what the objects did.

COULD: Use subordination to explain why the objects feel the way they do

08.02.22

I can interpret pictograms

Starter for ten

What is the difference between the largest and smallest **even** numbers?

12 10 205 1 57 5

Remember to spend 10 minutes on times table rock stars

Use the video found here to support your learning:

Interpret pictograms (2, 5 and 10)

1 Dora, Dexter and Jack play basketball at break time.

They record the goals they score in a pictogram.

Name	Goals
Dora	🏀🏀
Dexter	🏀🏀🏀🏀
Jack	🏀🏀🏀🏀🏀

Key

🏀 = 2 goals

a) Complete the sentences.

Dora scores ☐ goals.

Dexter scores ☐ goals.

Jack scores ☐ goals.

b) How many goals do they score altogether?

☐

c) How many more goals does Jack score than Dexter?

☐

d) How many ways could you work out the answer to part c)?

2 Two classes go on a trip to the zoo together.

There are two coaches to take both classes.

	Coach 1
Boys	☺☺
Girls	☺☺

	Coach 2
Boys	☺☺
Girls	☺☺☺☺

Key

☺ = 10 children

Tick the correct answer.

a) Which coach has more boys?

Coach 1 **Coach 2** **They have the same**

© White Rose Maths 2019

b) Which coach has more girls?

Coach 1 **Coach 2** **They have the same**

c) How many girls are there in total? ☐

d) How many more girls than boys are there on Coach 2? ☐

e) How many more girls than boys are there on the trip to the zoo? ☐

f) How did you work out the answer to part e)?

3 At the zoo, Mo keeps a record of how many big cats he sees.

Big Cat	
Leopard	🐾 🐾 🐾
Cheetah	🐾 🐾 🐾 🐾
Lion	🐾 🐾
Tiger	🐾 🐾 🐾 🐾 🐾

Key

🐾 = 2 big cats

a) Choose a word to complete the sentence.

more fewer

There are _____ leopards than lions.

There are _____ lions than cheetahs.

b)

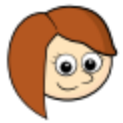

If I add the number of cheetahs and lions together then it will be equal to the number of tigers.

Is Rosie correct? _____

How do you know?

c)

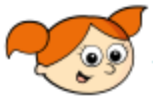

Each 🐾 represents 2 big cats so I can just double the amount of 🐾 and that will be how many big cats there are.

Is Alex correct? _____

How do you know?

Tuesday 8th February 2022

I can research the benefits of tap and bottled water.

Which would you prefer to drink? Why? Discuss.

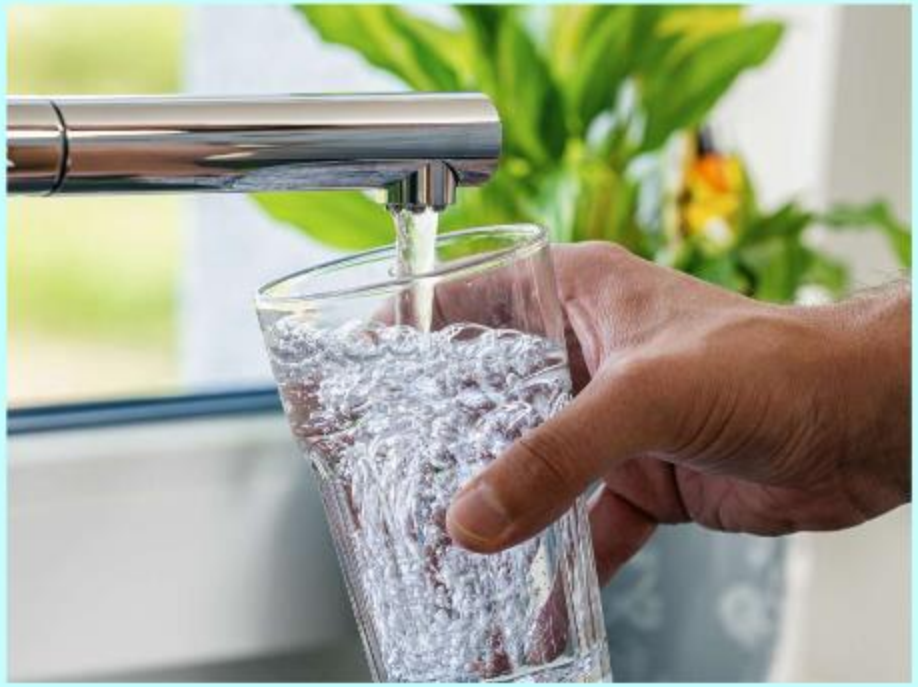

tap water

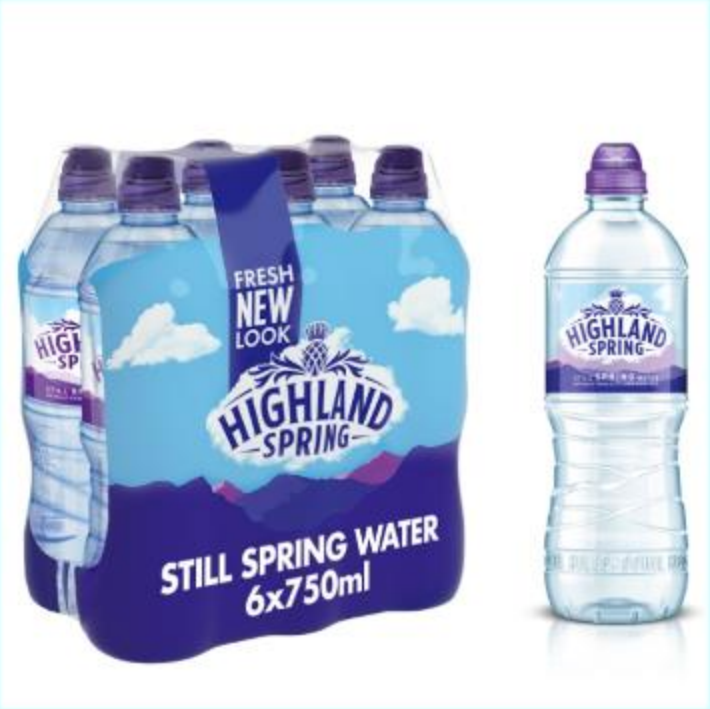

bottled water

Tuesday 8th February 2022

I can research the benefits of tap and bottled water.

Let's have a look at some of the facts about tap and bottled water:

https://www.youtube.com/watch?v=XbxQy5En5Rw

https://www.youtube.com/watch?v=Se12y9hSOM0&t=108s

Whilst watching, make notes about the reasons why people drink either bottled or tap water.

What are the good things about drinking tap water?

Are there any benefits to bottled water?

Tuesday 8th February 2022

I can research the benefits of tap and bottled water.

Use your notes to create a page showing what you have learnt.

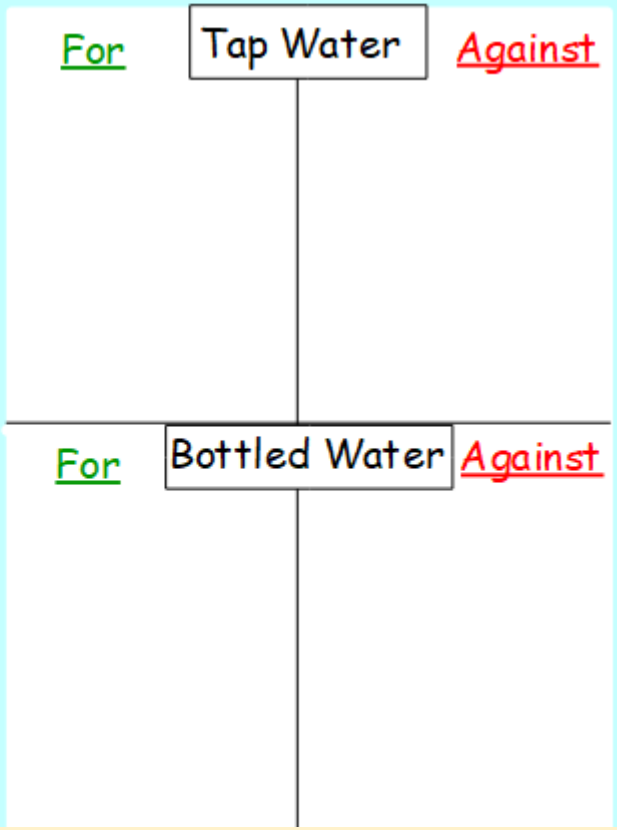

You may want to split your page like this example.

Use text and images.